Representing Numbers

3-Digit Numbers

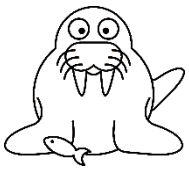

Represent the following numbers in different ways.

403

Words: _____

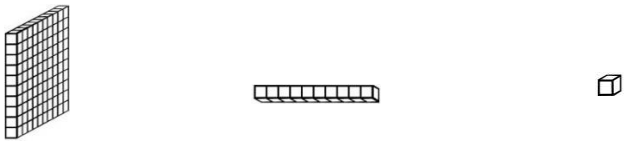

_____ hundreds _____ tens _____ ones

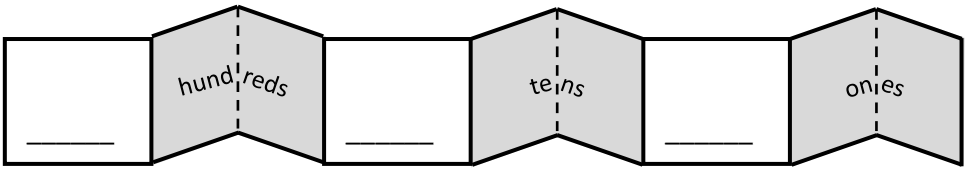

_____ + _____ + _____ = 403

607

Words: _____

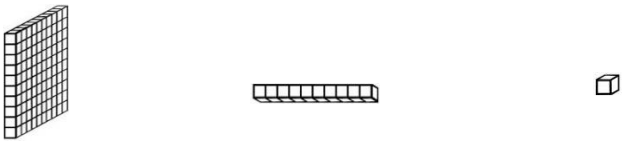

_____ hundreds _____ tens _____ ones

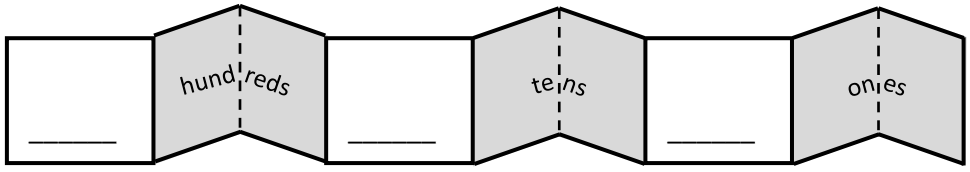

_____ + _____ + _____ = 607

What numbers are shown below? Write in digits.

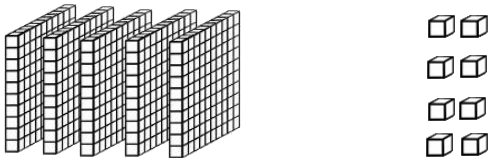

_____

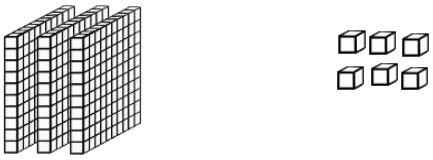

_____

EASYTEACHING.NET