# Representing Numbers

3-Digit Numbers

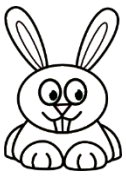

Represent the following numbers in different ways.

308

Words: _____

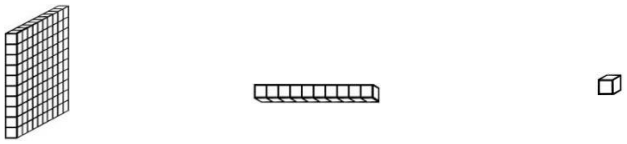

_____ hundreds _____ tens _____ ones

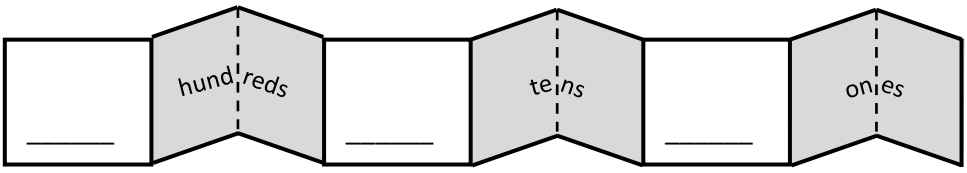


_____ + _____ + _____ = 308

106

Words: _____

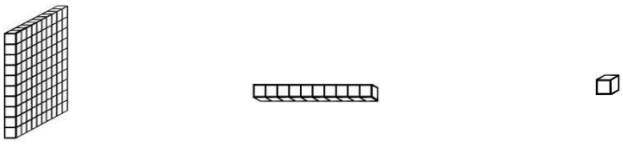

_____ hundreds _____ tens _____ ones

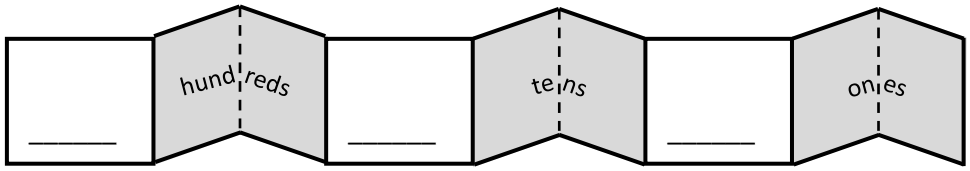


_____ + _____ + _____ = 106

What numbers are shown below? Write in digits.

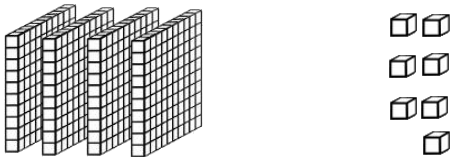

_____

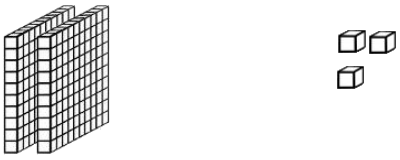

_____

EASYTEACHING.NET