Representing Numbers

4-Digit Numbers

Represent the following numbers in different ways.

7 226

Words: _____

_____

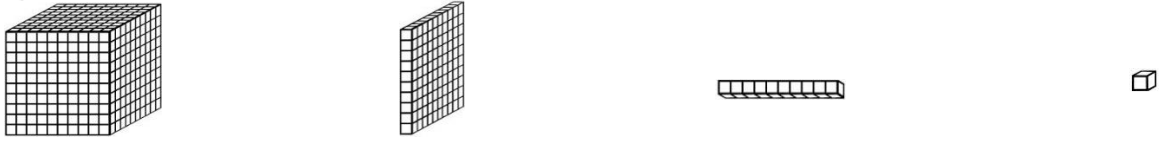

_____ thousands _____ hundreds _____ tens _____ ones

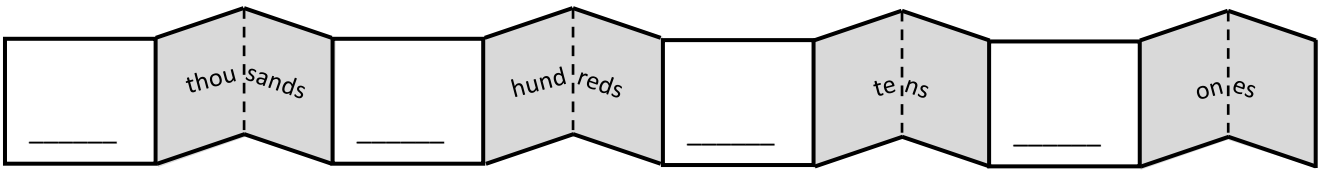

5 347

Words: _____

_____

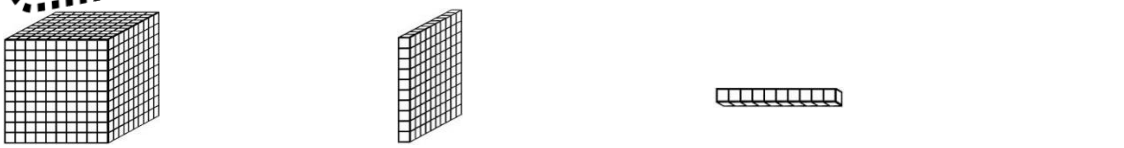

_____ thousands _____ hundreds _____ tens _____ ones

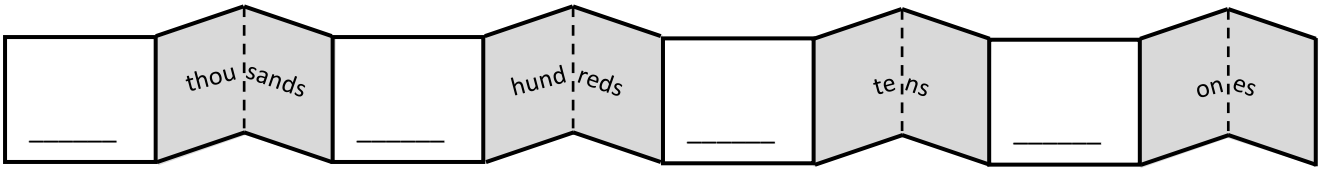

What numbers are shown below? Write in digits.

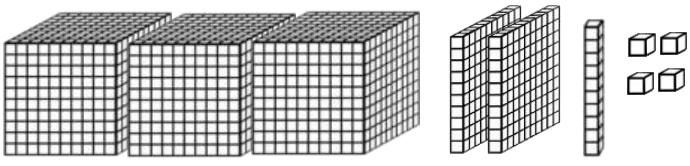

_____

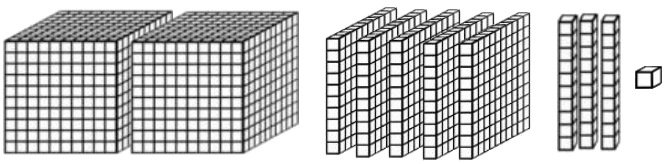

_____

EASYTEACHING.NET