Representing Numbers

4-Digit Numbers

Represent the following numbers in different ways.

2 342

Words: _____

_____

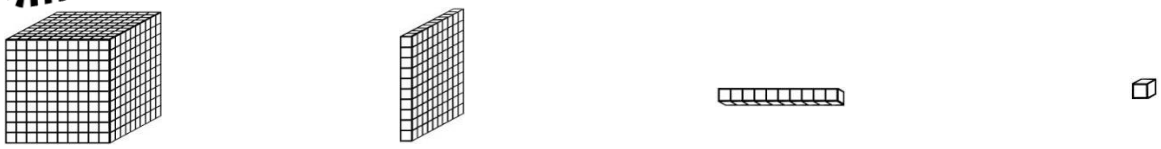

_____ thousands _____ hundreds _____ tens _____ ones

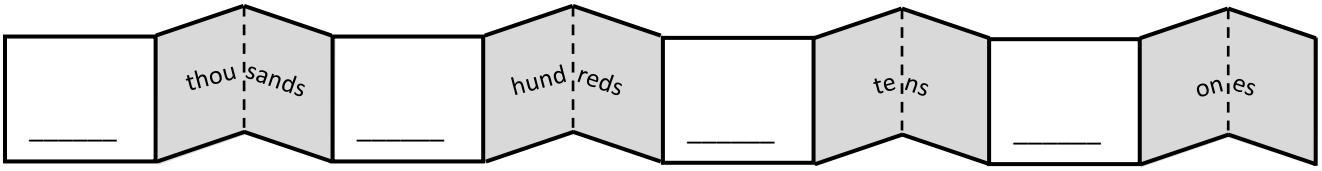

8 271

Words: _____

_____

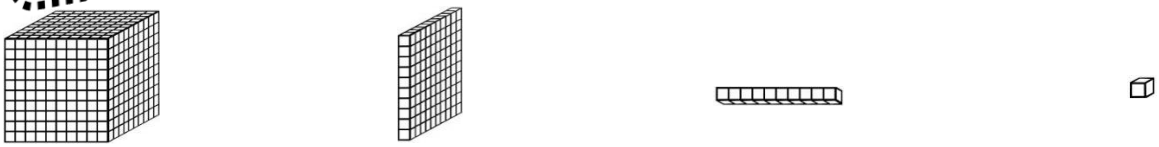

_____ thousands _____ hundreds _____ tens _____ ones

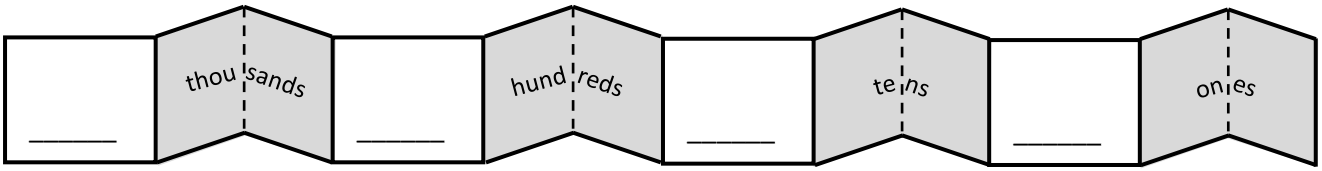

What numbers are shown below? Write in digits.

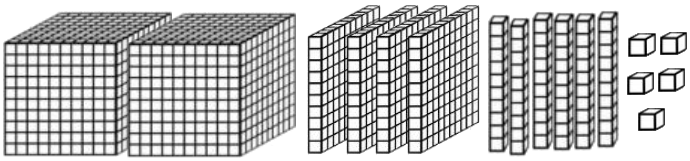

_____

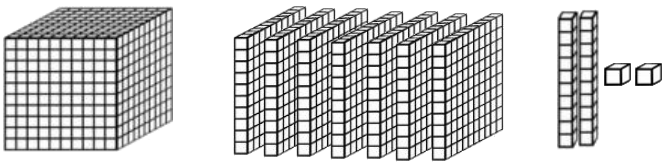

_____

EASYTEACHING.NET