Double, Plus 1

Addition & Subtraction Strategies

Solve the double facts to help work out each near double fact.

1. Double 3

   3 + 4 = ____

2. Double 5

   5 + 6 = ____

3. Double 2

   2 + 3 = ____

4. Double 7

   7 + 8 = ____

5. Double 6

   6 + 7 = ____

6. Double 4

   4 + 5 = ____

7. Double 8

   8 + 9 = ____

8. Double 10

   10 + 11 = ____

9. Double 9

   9 + 10 = ____

10. Double 5

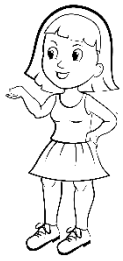

    Double, then add 2

    5 + 7 = ____

Choose one of the facts above. Explain another way you could solve it.