Symmetry

Draw lines of symmetry on the following shapes. Remember:

- Some shapes have more than one line of symmetry.
- Not all the shapes are symmetrical.

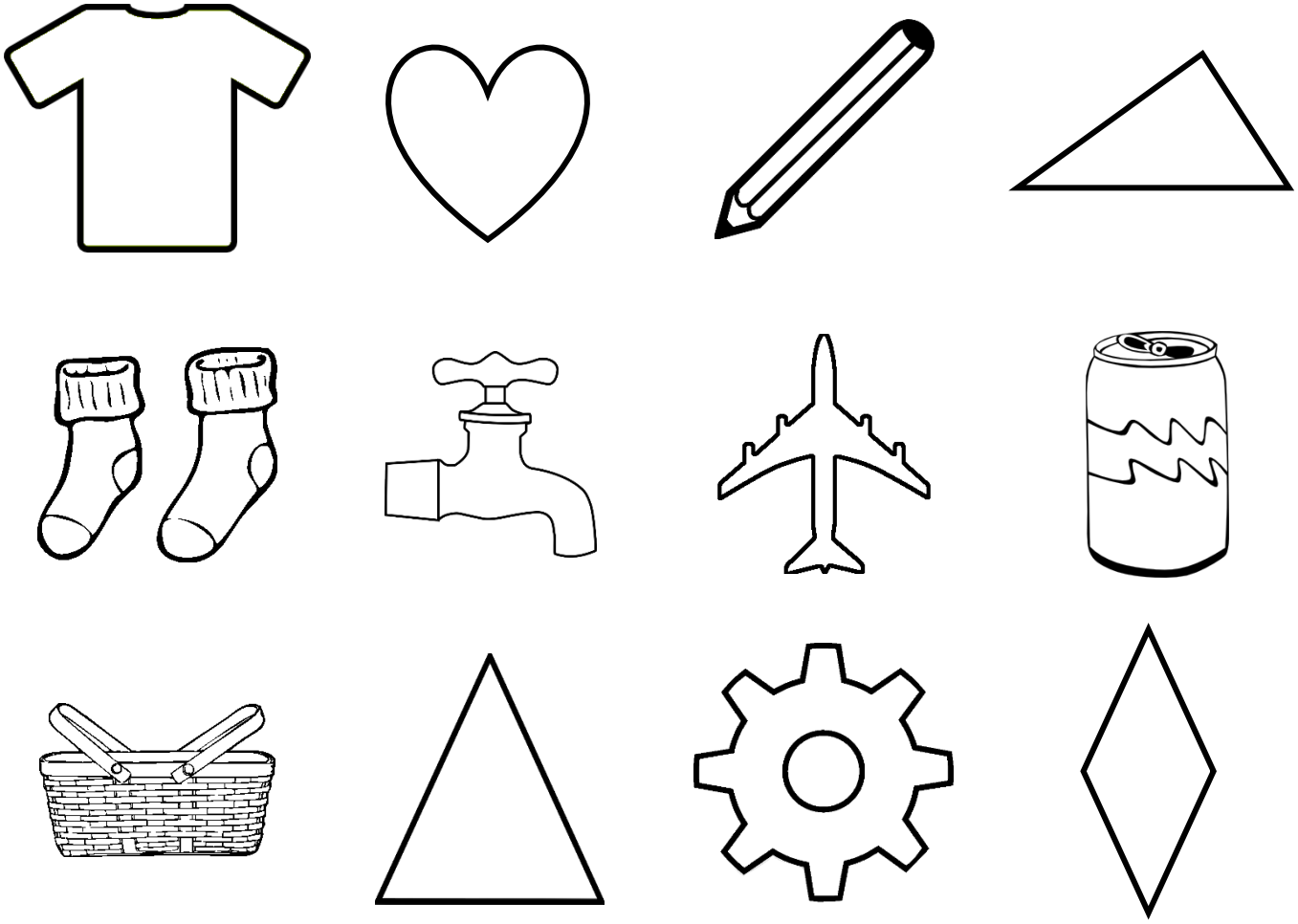

Finish drawing the following symmetrical shapes!

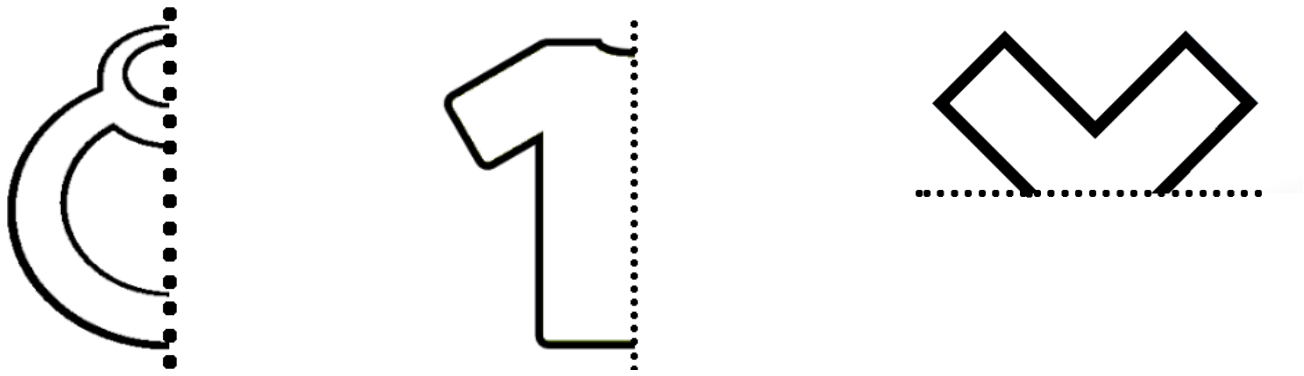

Symmetry Answers

Draw lines of symmetry on the following shapes. Remember:

- Some shapes have more than one line of symmetry.
- Not all the shapes are symmetrical.

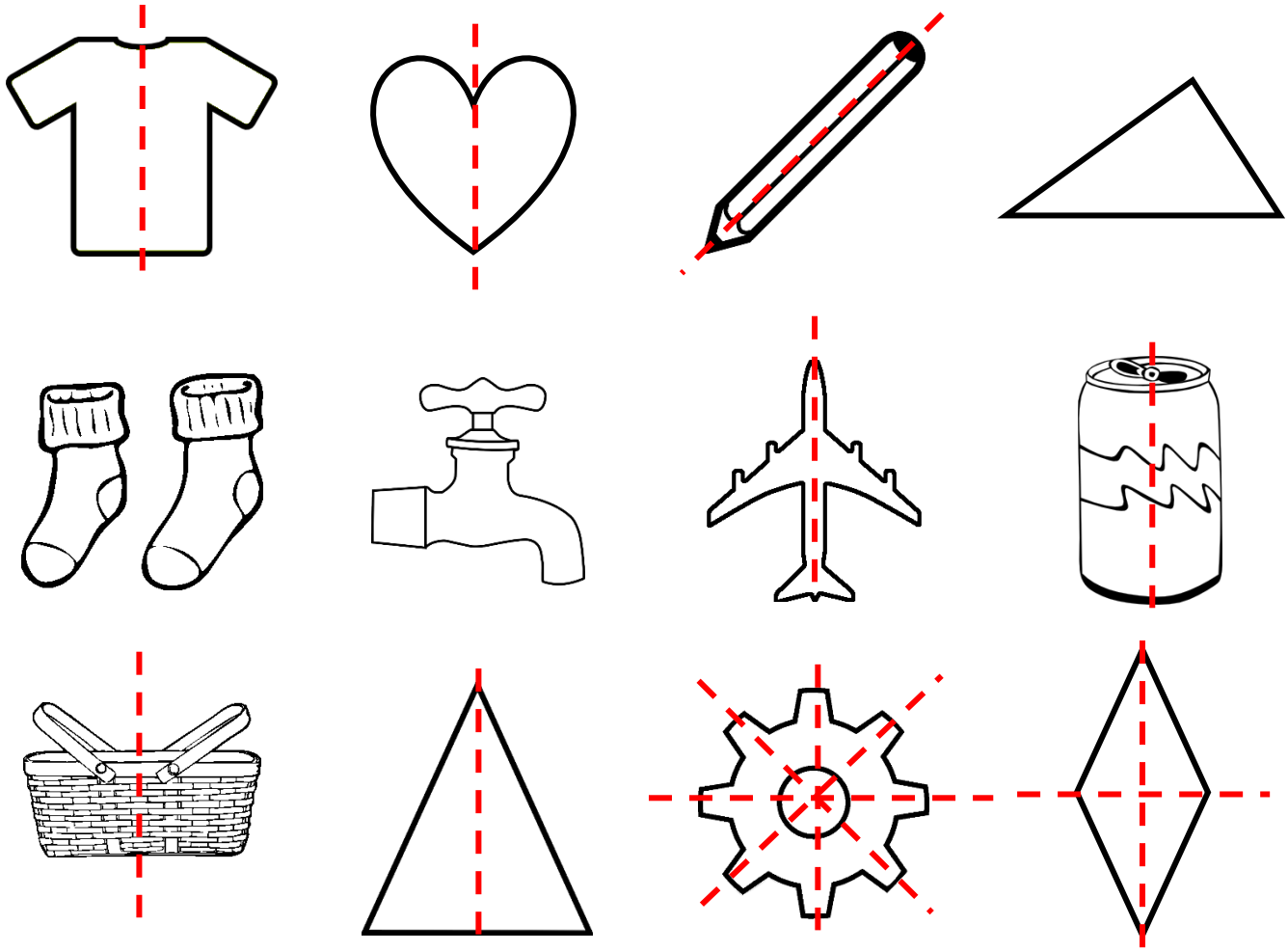

Finish drawing the following symmetrical shapes!

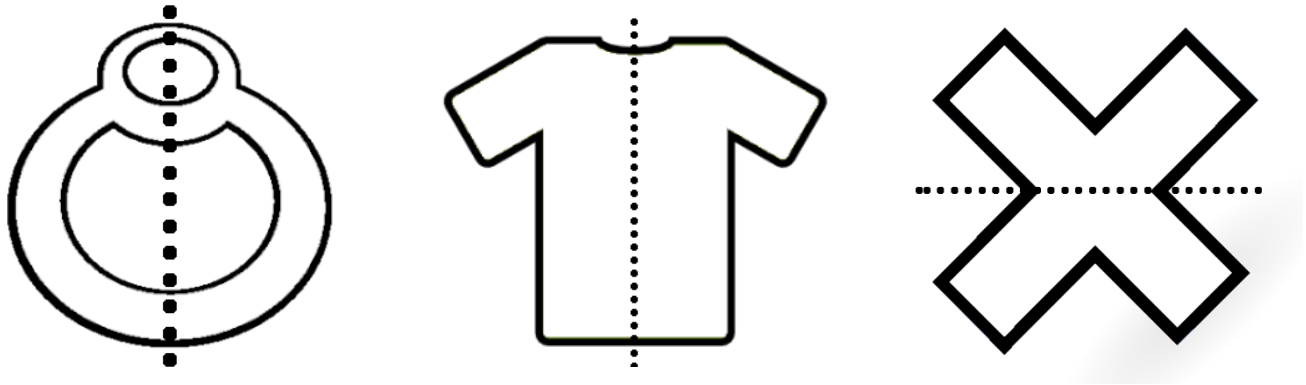