Time Match

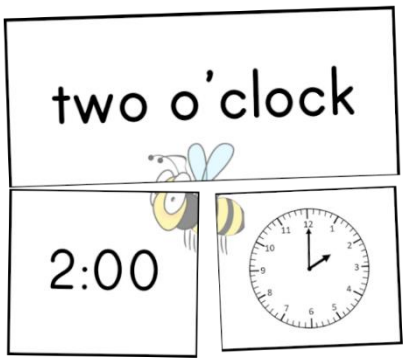

Match the representations of o'clock and half past times.

EASYTEACHING.NET

half past 3	two o'clock
3:30 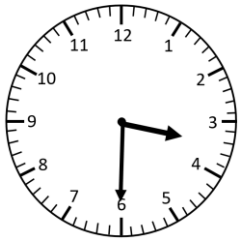	2:00 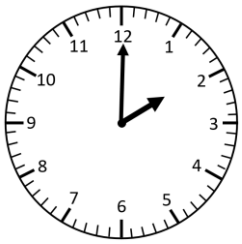

half past 9	half past 7
9:30 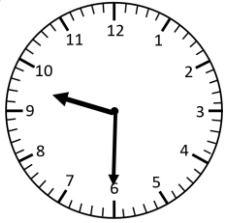	7:30 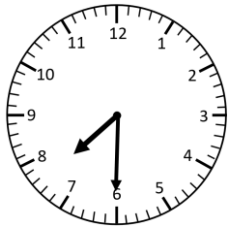

five o'clock	half past 10
5:00 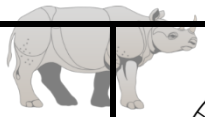 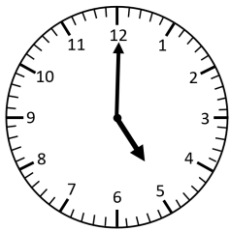	10:30 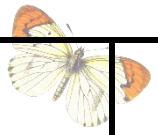 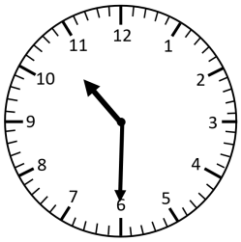

half past 1	half past 5
1:30 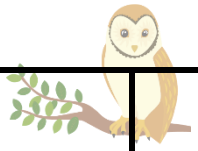 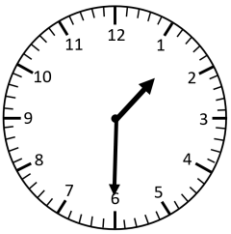	5:30 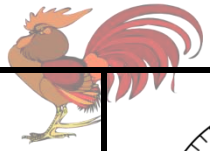 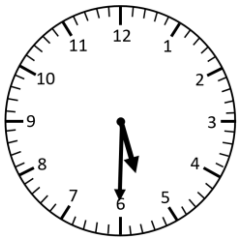

nine o'clock	four o'clock
9:00 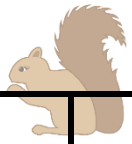 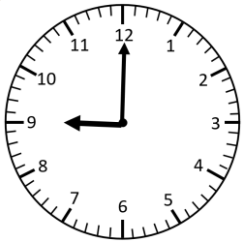	4:00 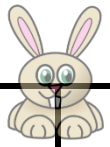 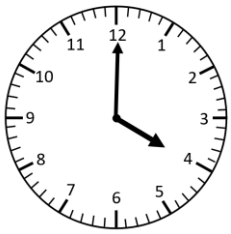

EASYTEACHING.NET