# Representing Time on Digital Clocks

5 Minute Intervals

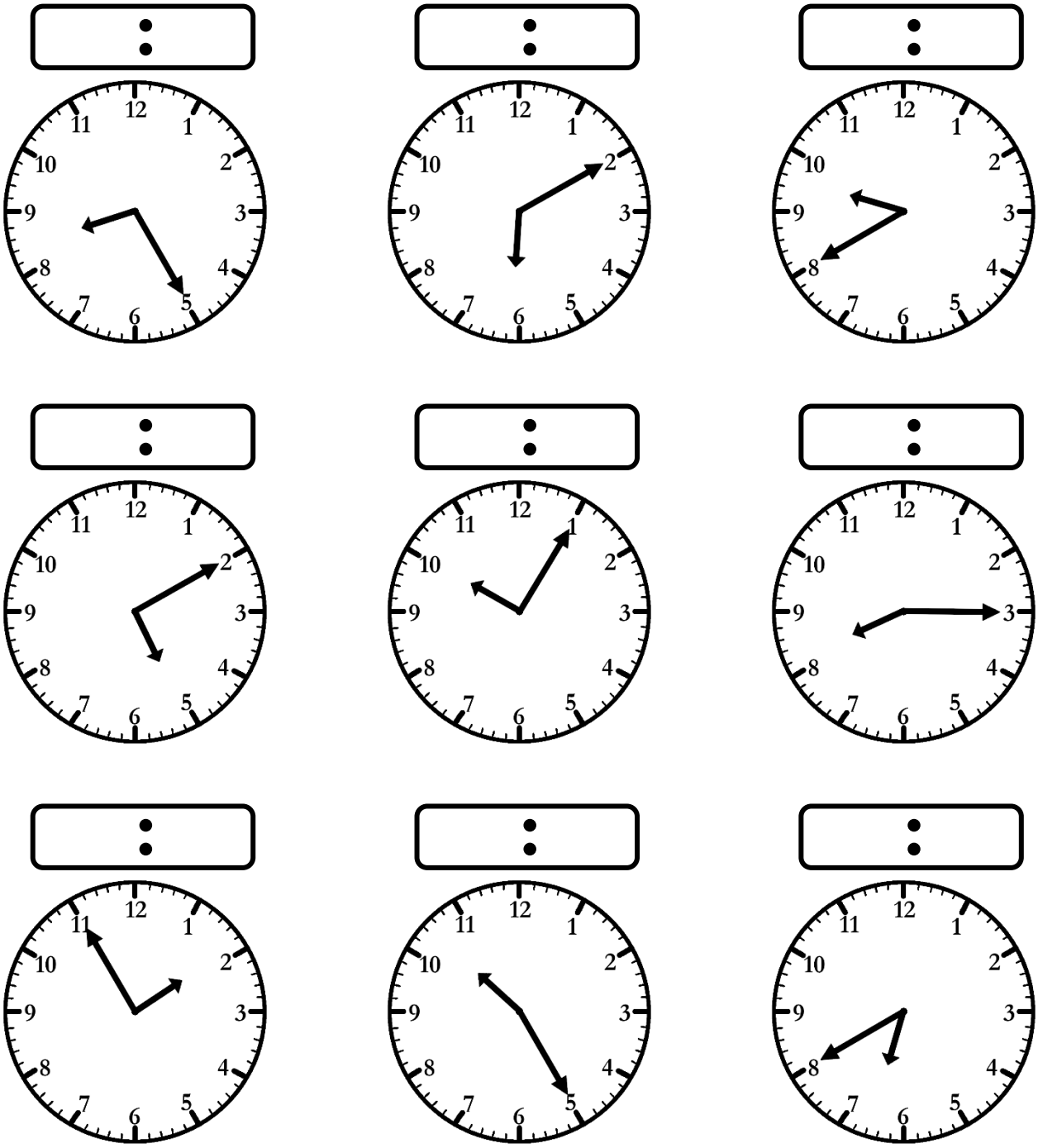

Write the times on the digital clocks to match the times shown on the analogue clocks.

**What is something that takes...**

...about an hour?

...about 2 hours?

# Representing Time on Digital Clocks Answers

5 Minute Intervals

Write the times on the digital clocks to match the times shown on the analogue clocks.

8:25

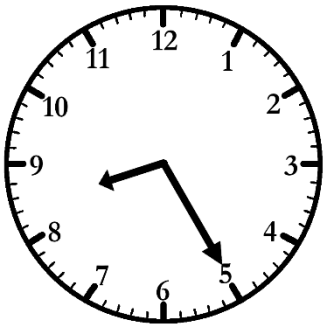

6:10

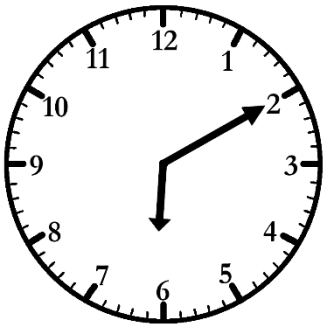

9:40

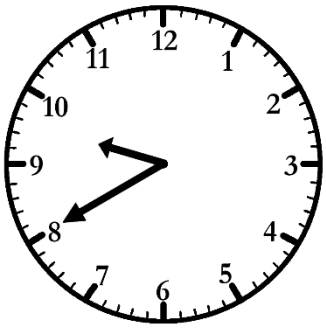

5:10

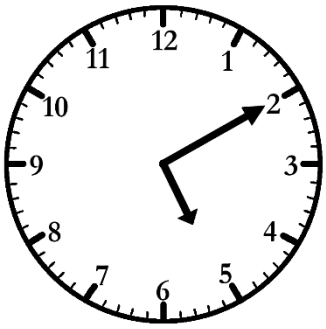

10:05

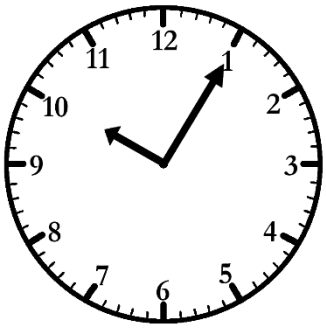

8:15

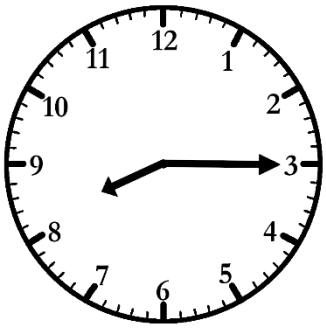

1:55

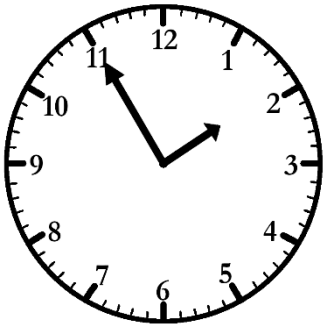

10:25

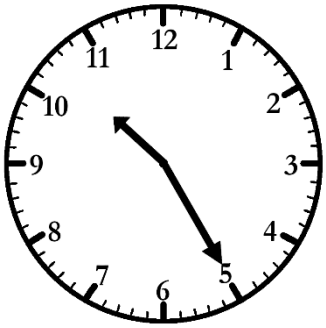

6:40

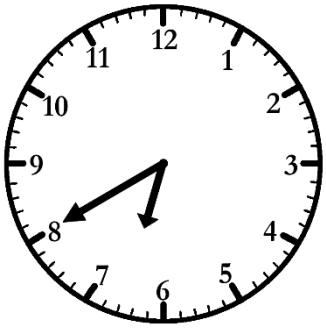

**What is something that takes...**

...about an hour?

Answers will vary

...about 2 hours?

Answers will vary

EASYTEACHING.NET