Representing Time on Digital Clocks

5 Minute Intervals

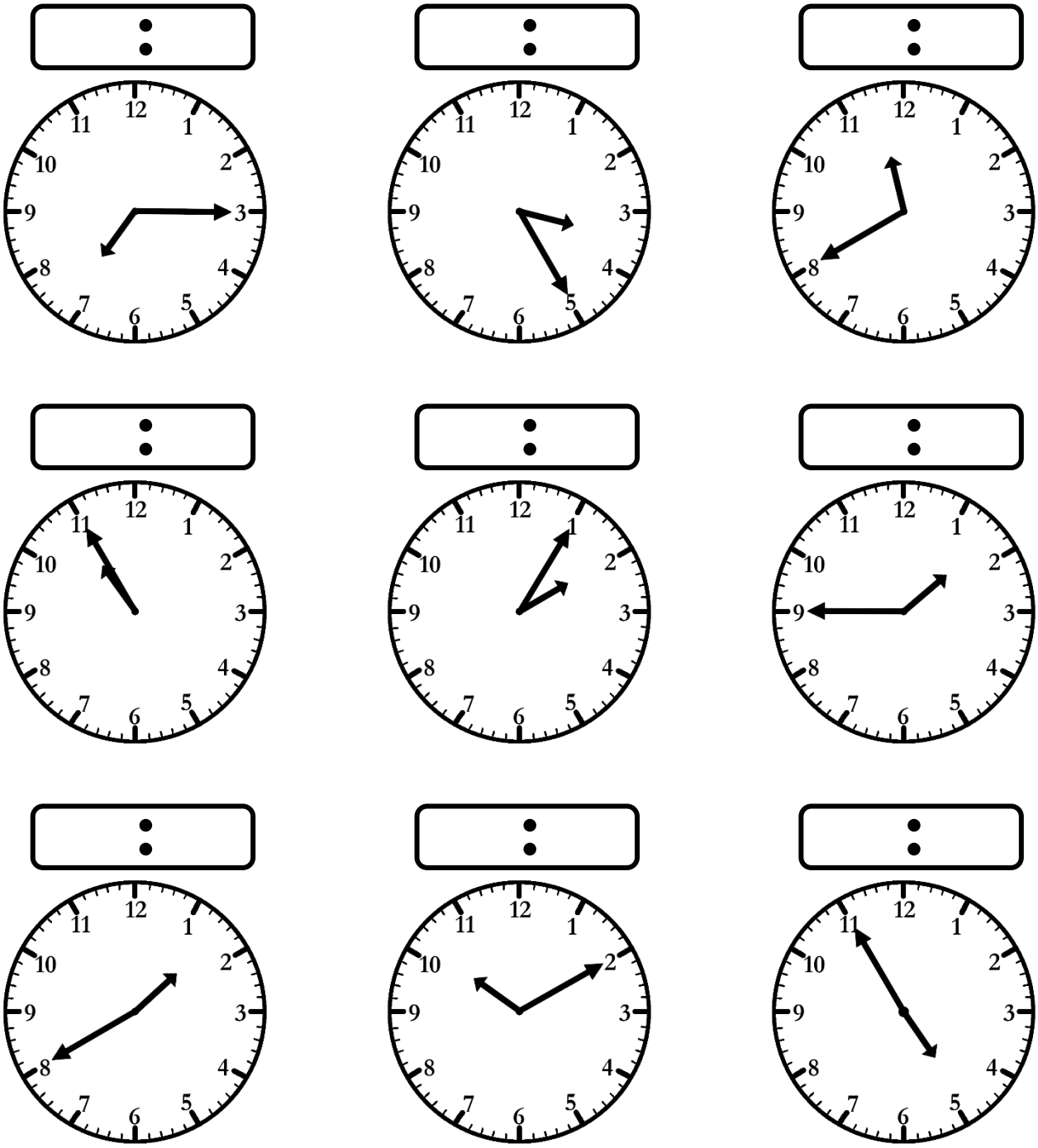

Write the times on the digital clocks to match the times shown on the analogue clocks.

What is something that takes…

…about an hour?

…about 2 hours?

Representing Time on Digital Clocks Answers

5 Minute Intervals

Write the times on the digital clocks to match the times shown on the analogue clocks.

7:15

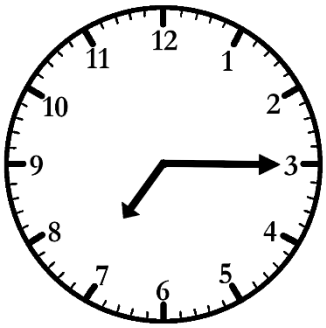

3:25

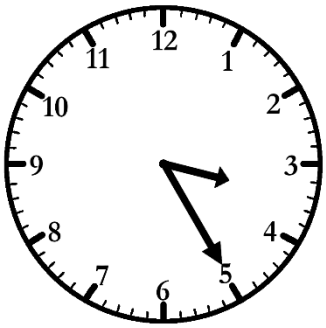

11:40

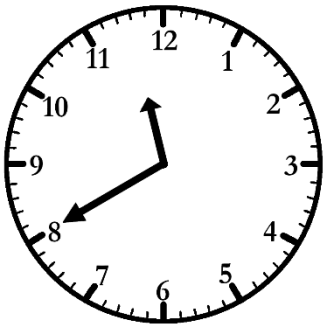

10:55

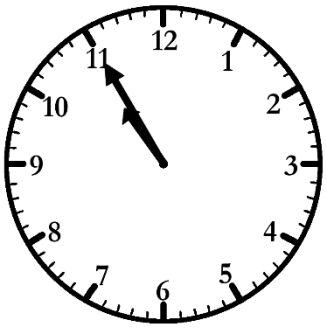

2:05

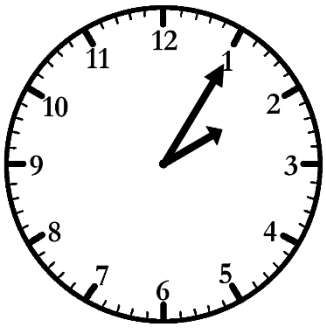

1:45

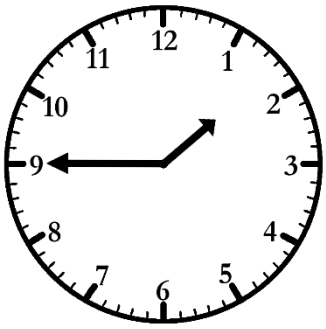

1:40

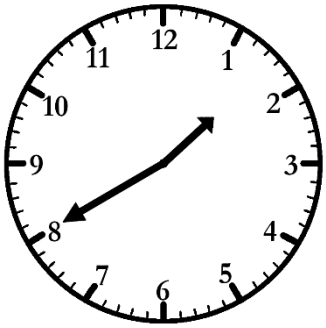

10:10

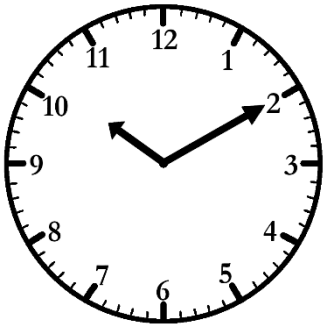

4:55

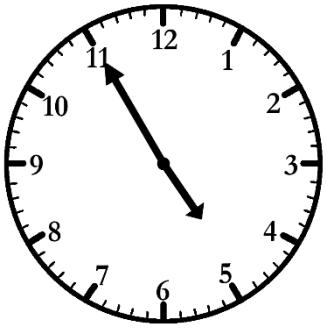

What is something that takes...

...about an hour?

Answers will vary

...about 2 hours?

Answers will vary

EASYTEACHING.NET