Representing Time on Digital Clocks

5 Minute Intervals

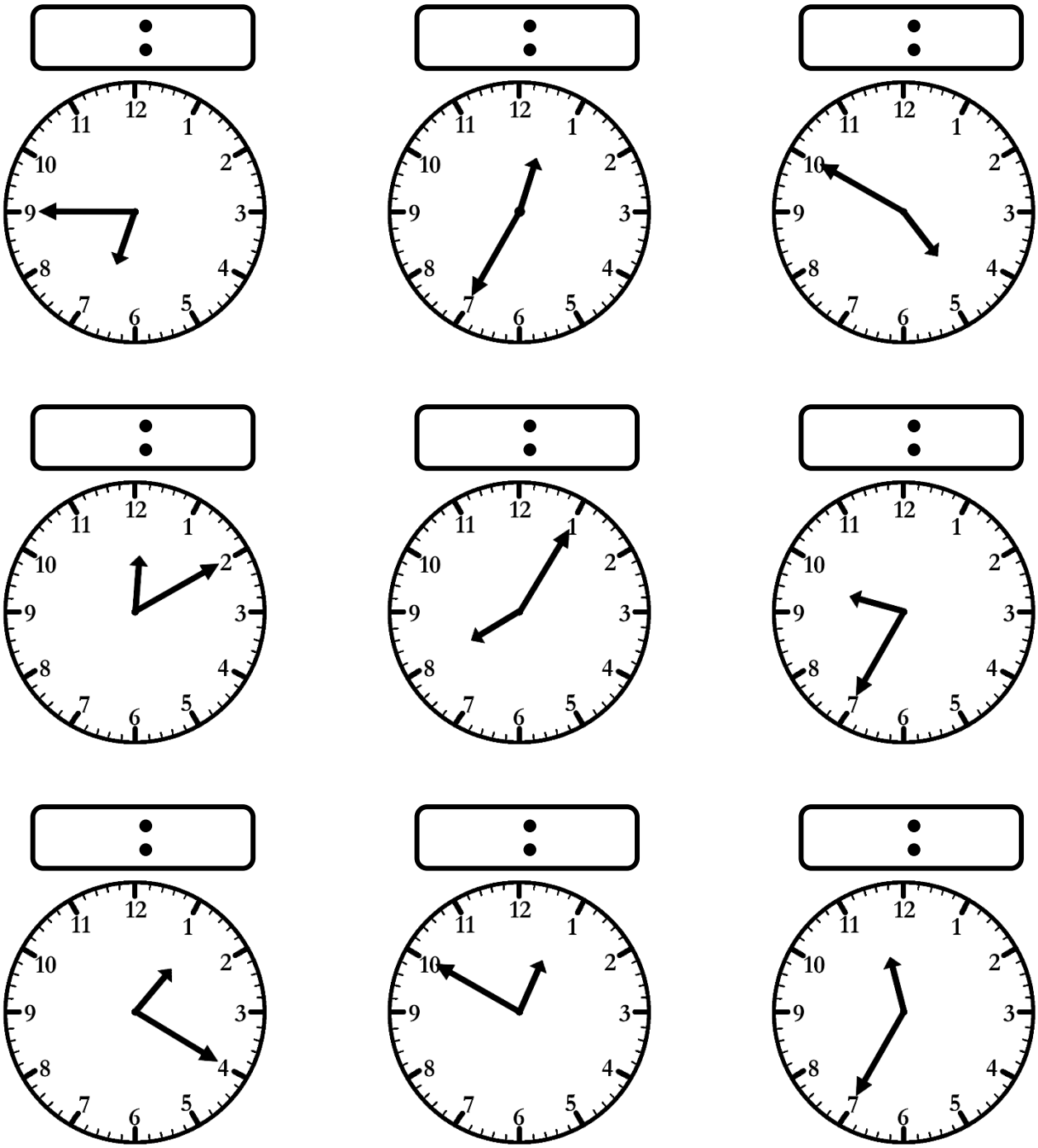

Write the times on the digital clocks to match the times shown on the analogue clocks.

What is something that takes…

…about a minute?

…about 5 minutes?

EASYTEACHING.NET

Representing Time on Digital Clocks Answers

5 Minute Intervals

Write the times on the digital clocks to match the times shown on the analogue clocks.

6:45

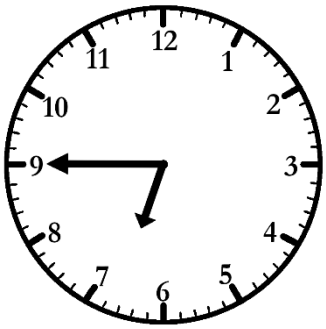

12:35

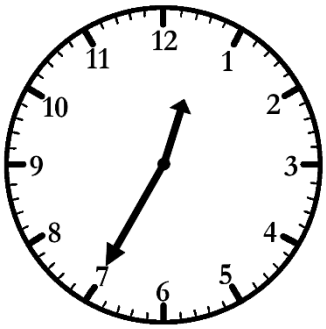

4:50

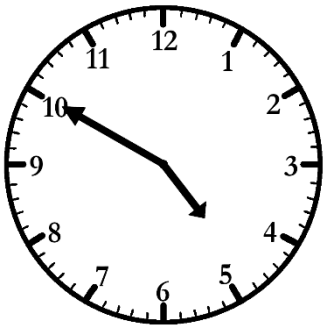

12:10

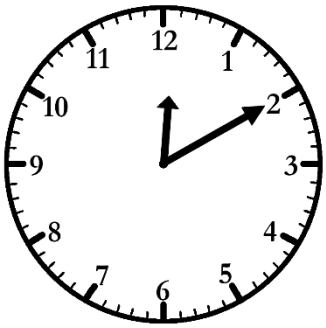

8:05

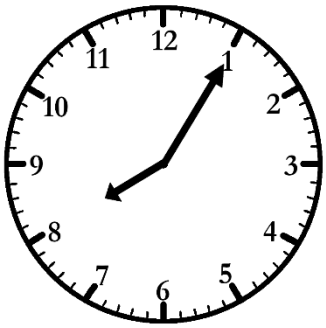

9:35

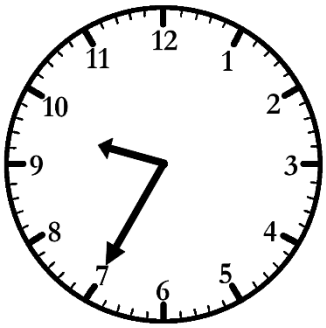

1:20

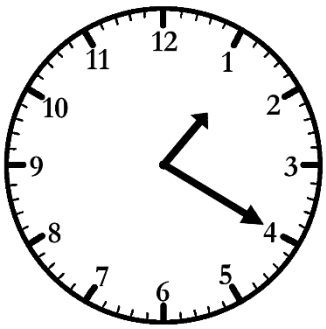

12:50

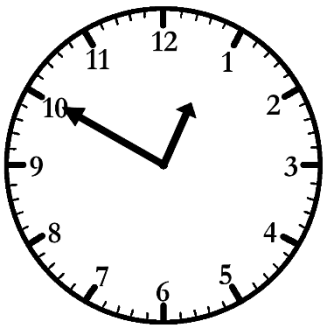

11:35

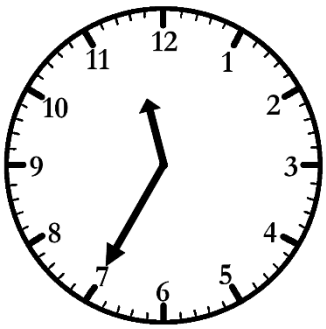

What is something that takes...

...about a minute?

Answers will vary

...about 5 minutes?

Answers will vary

EASYTEACHING.NET