Representing Time on Digital Clocks

Minute Intervals

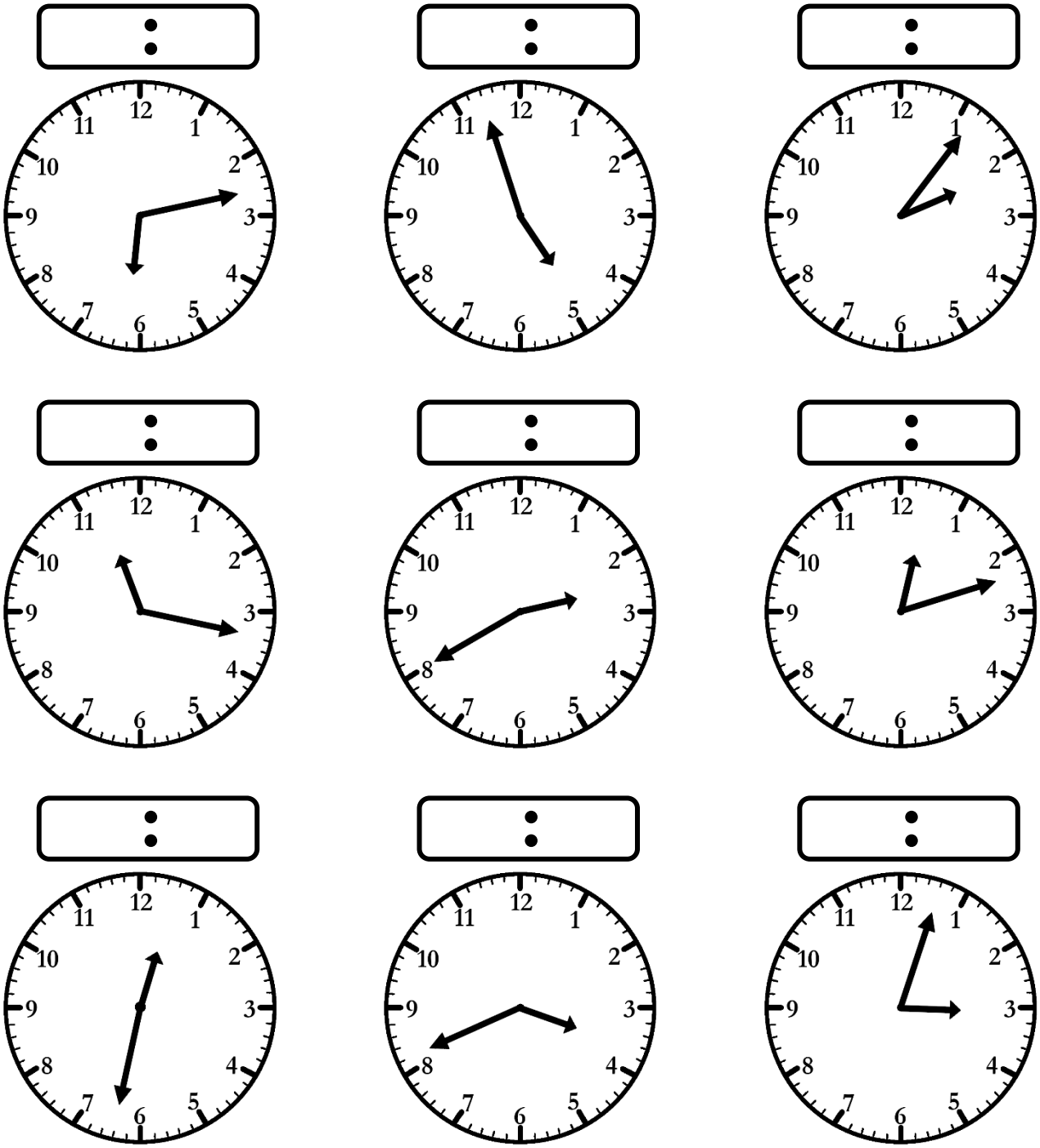

Write the times on the digital clocks to match the times shown on the analogue clocks.

How many...

...hours in a day? ...hours in 2 days? ...hours in 2 and a half days? ...hours in a week?

Representing Time on Digital Clocks Answers

Minute Intervals

Write the times on the digital clocks to match the times shown on the analogue clocks.

6:13

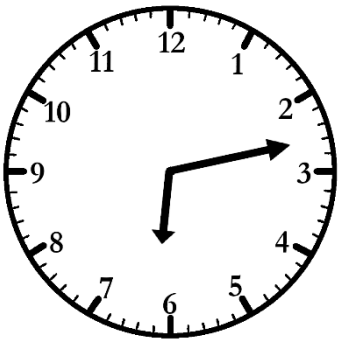

4:57

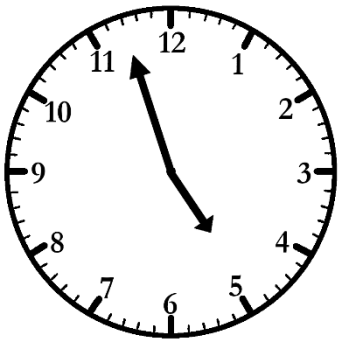

2:06

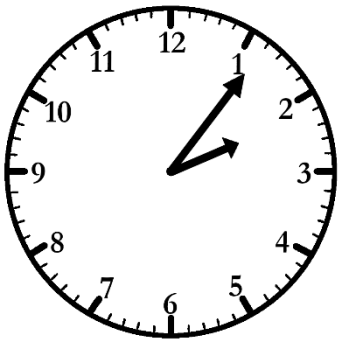

11:17

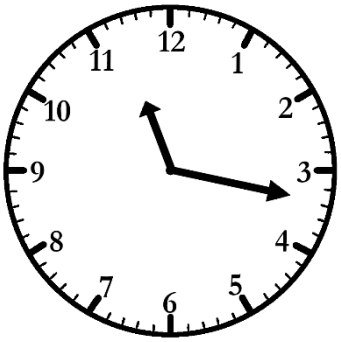

2:40

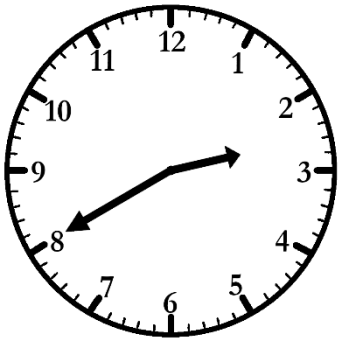

12:12

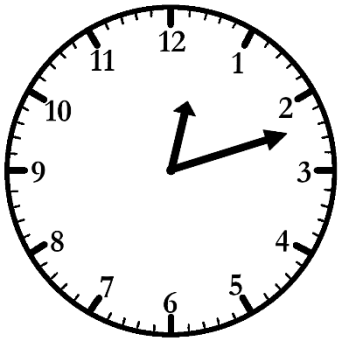

12:32

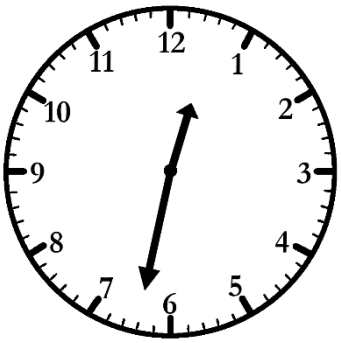

3:41

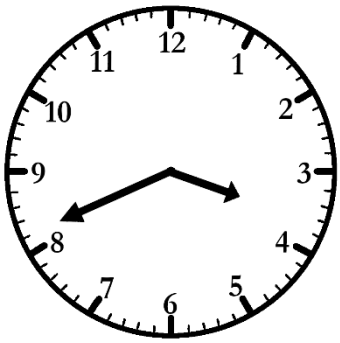

3:03

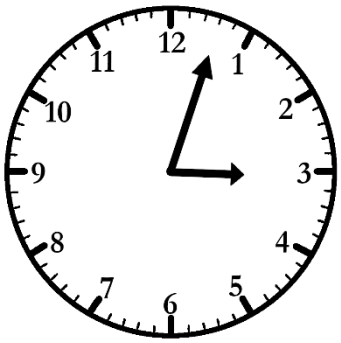

How many...

...hours in a day?	...hours in 2 days?	...hours in 2 and a half days?	...hours in a week?
24 hours	48 hours	60 hours	168 hours

EASYTEACHING.NET