Ordering Angles by Size

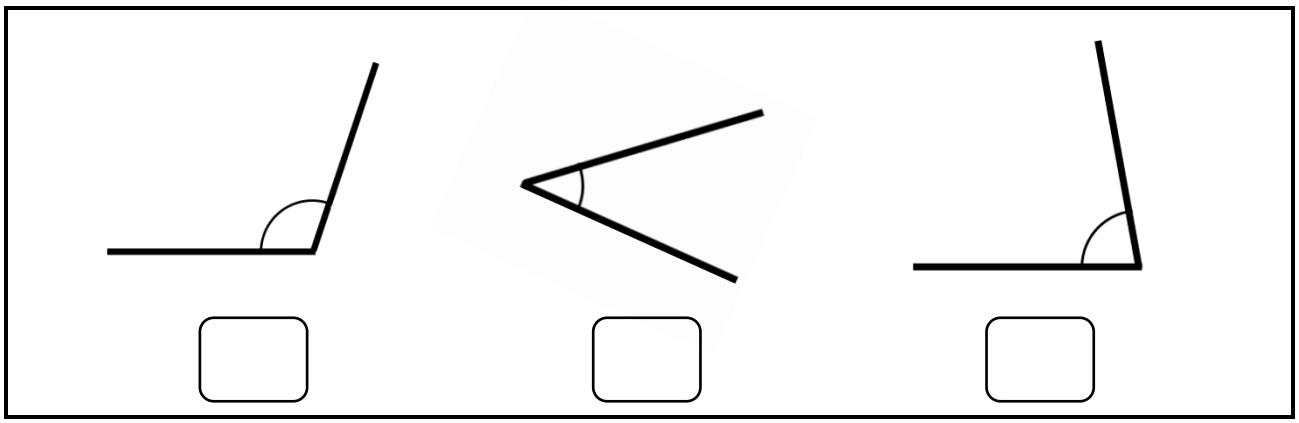

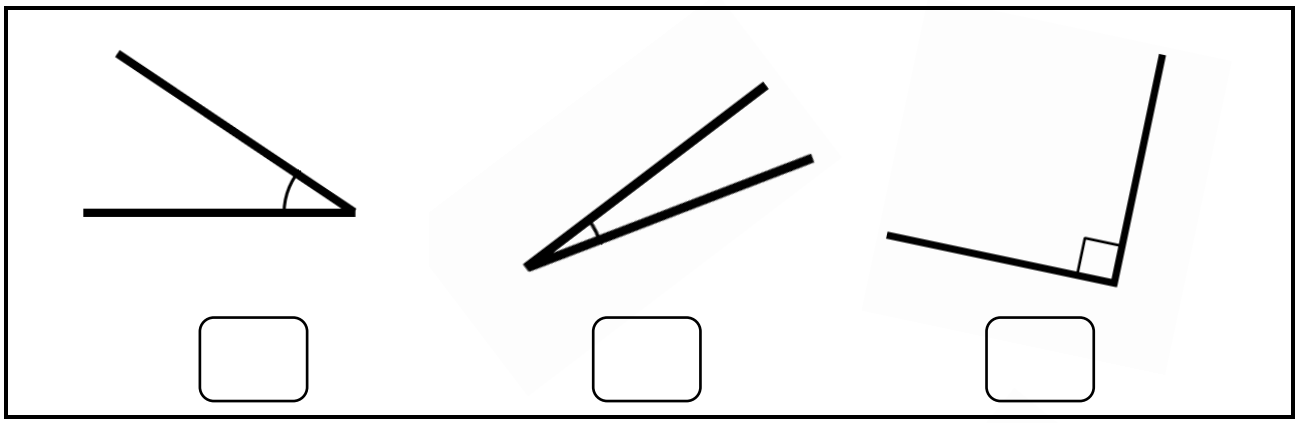

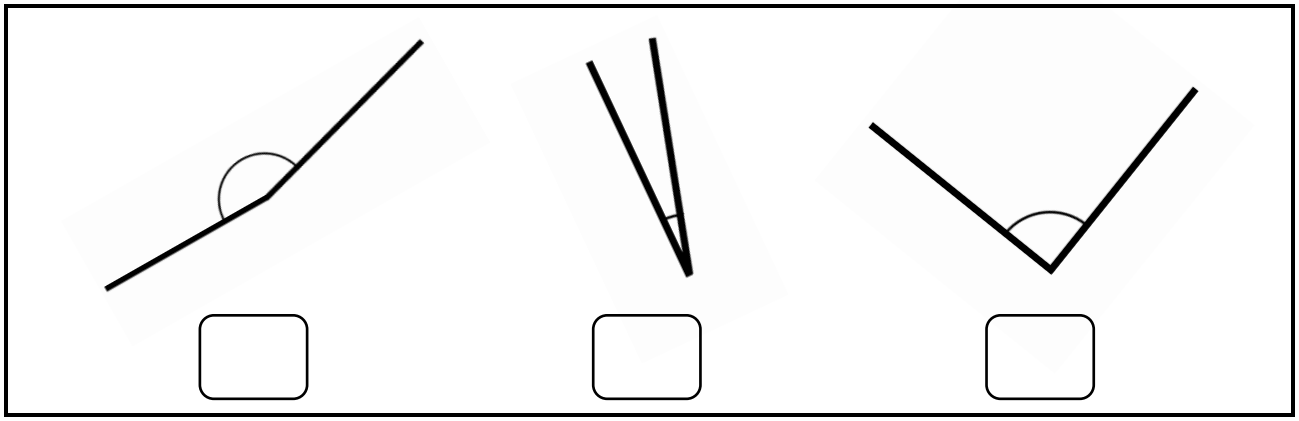

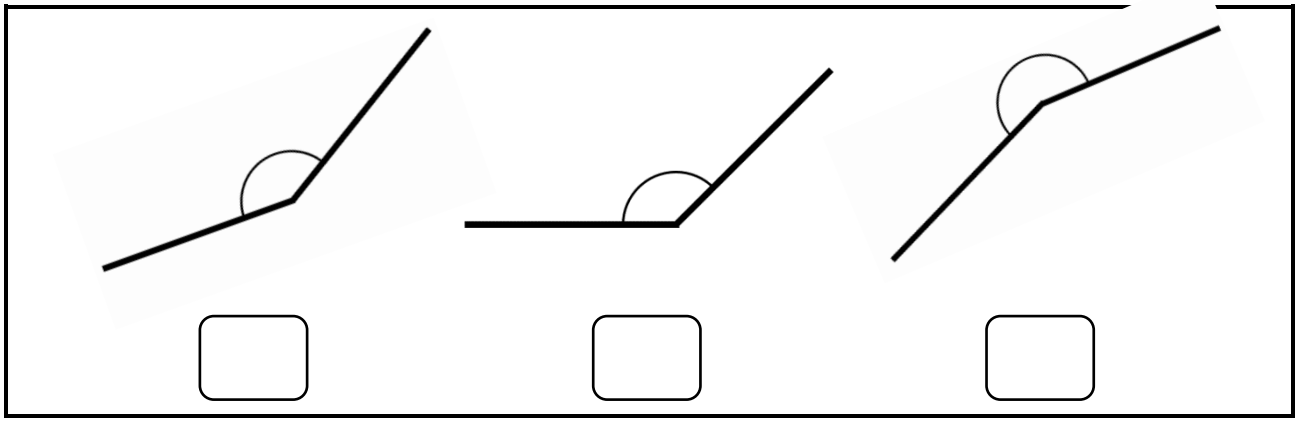

Label the angles in each set to order them from smallest (1) to largest (3).

EASYTEACHING.NET

Ordering Angles by Size Answers

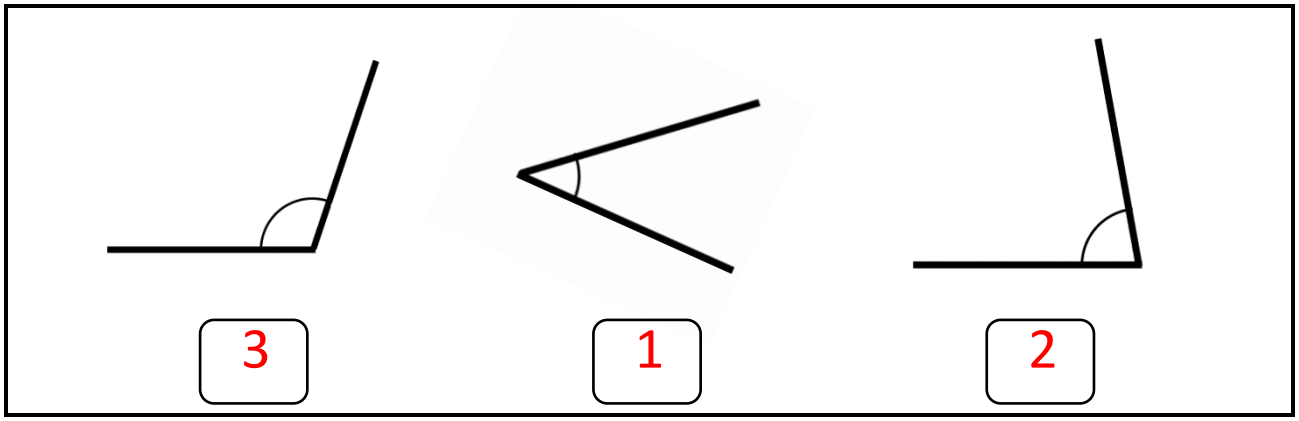

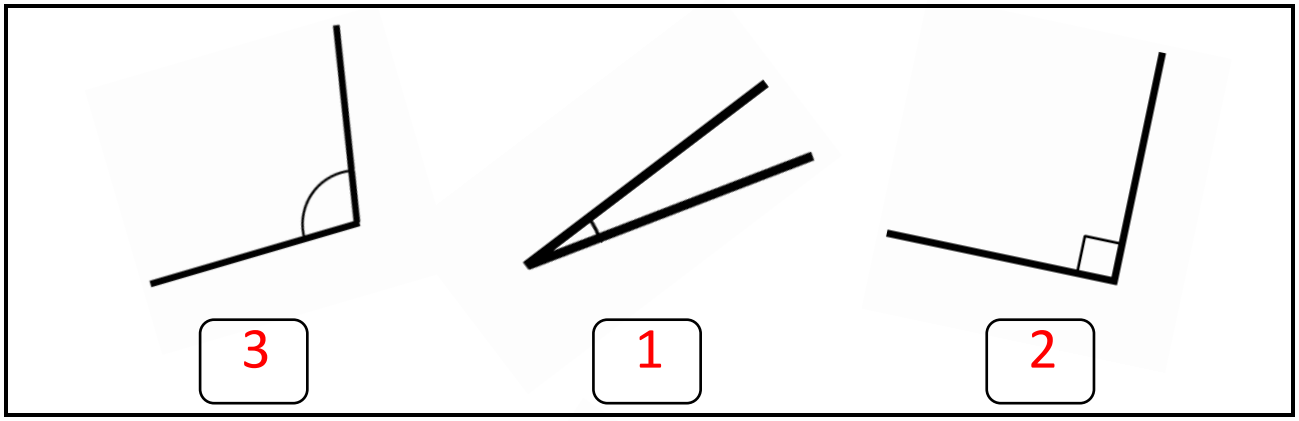

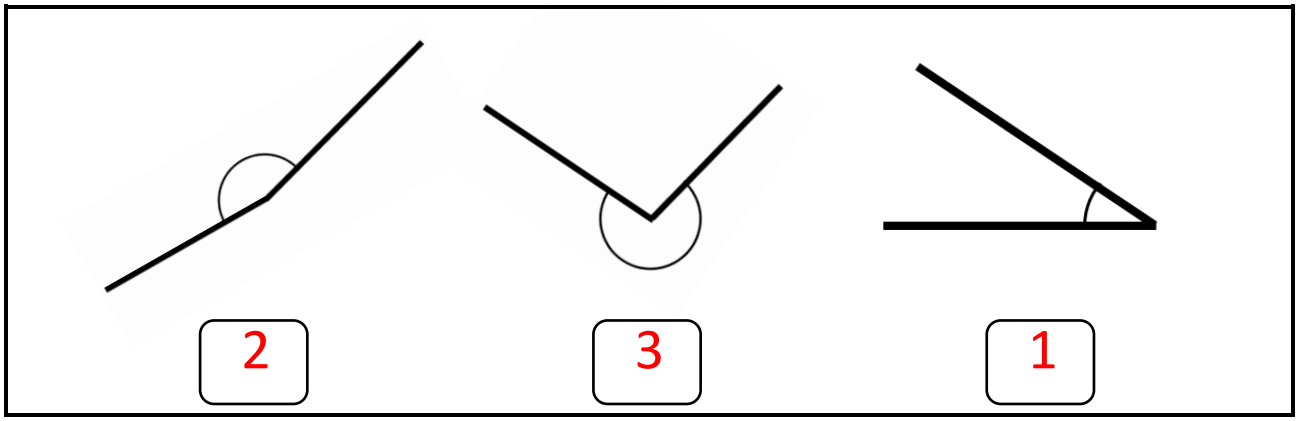

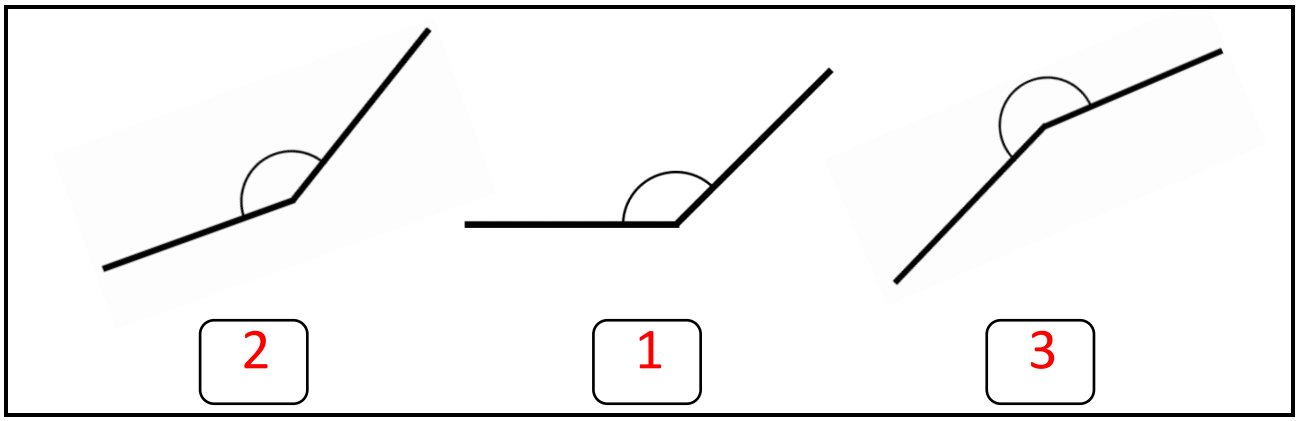

Label the angles in each set to order them from smallest (1) to largest (3).

EASYTEACHING.NET