Presenting Data

1B recorded the weather each day during April on the tally chart below.

Weather	Tally
Sunny	𝍸 𝍸 ||||
Windy	||||
Cloudy	𝍸 𝍸 𝍸 |
Rainy	𝍸 𝍸 |

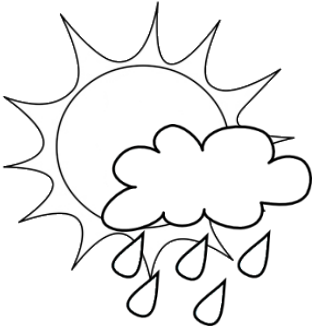

_____

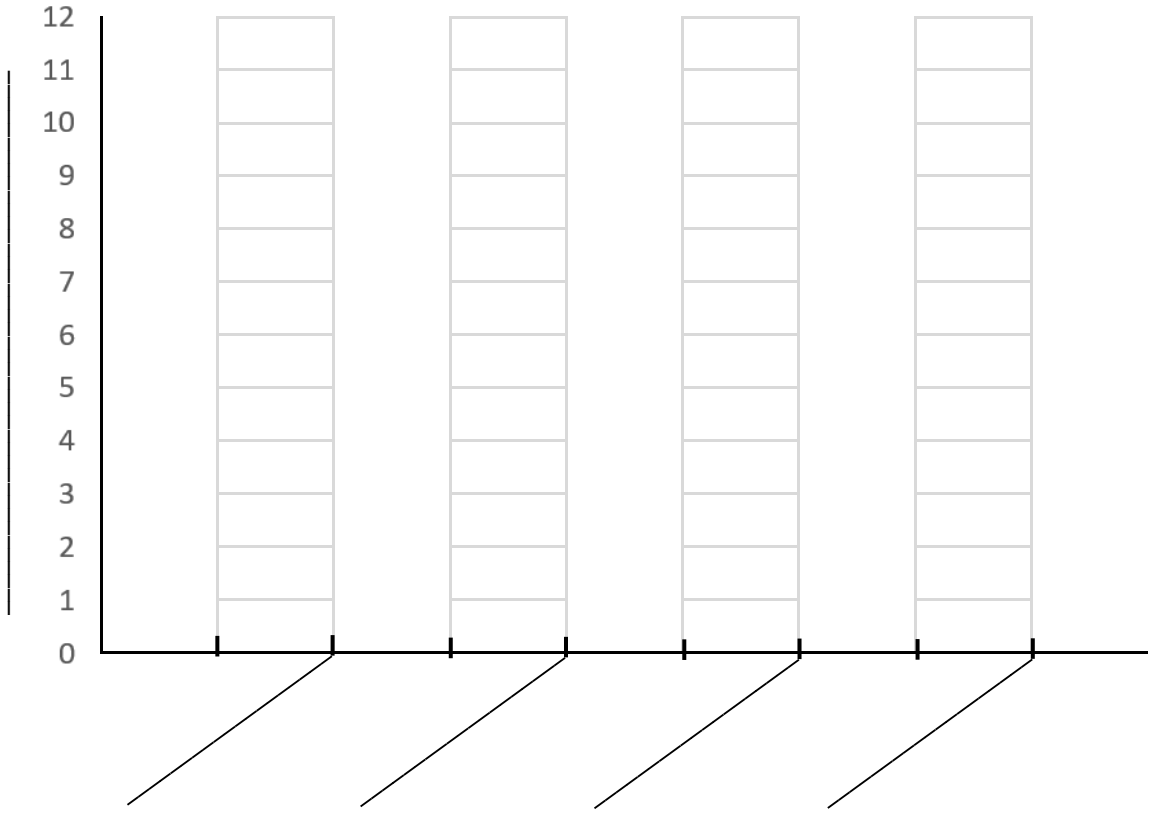

_____

1. Add the data to the empty bar graph (remember the titles).
2. Use the graph to answer the questions.
   a. How many days were sunny? _____
   b. There were more rainy days than _____ days.
   c. How many more cloudy days than sunny days were there? _____
   d. Which type of weather was there the most of? _____

EASYTEACHING.NET

Presenting Data Answers

1B recorded the weather each day during April on the tally chart below.

Weather	Tally
Sunny	卌 IIII
Windy	IIII
Cloudy	卌 卌 I
Rainy	卌 I

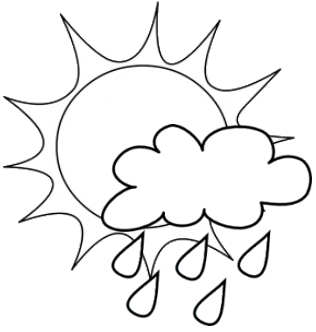

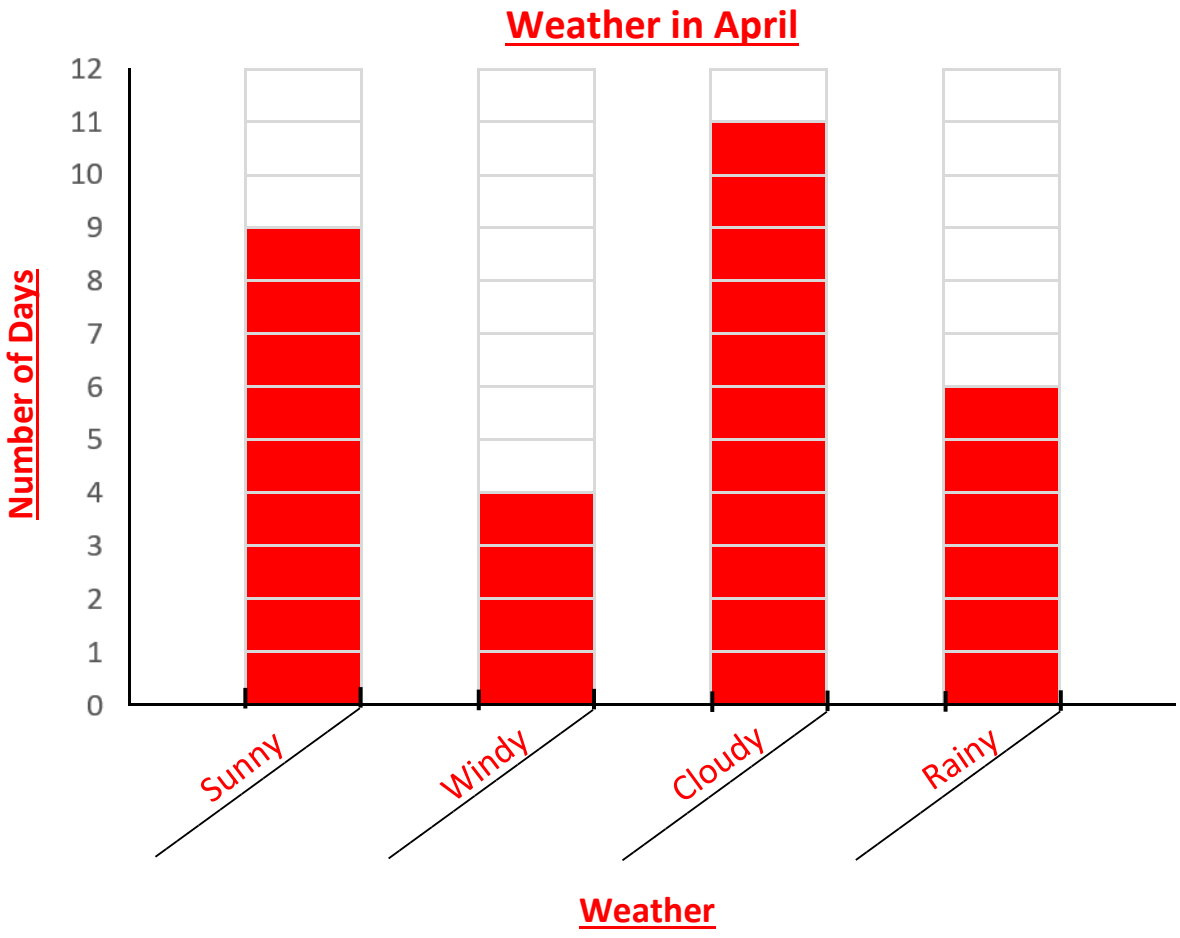

1. Add the data to the empty bar graph (remember the titles).
2. Use the graph to answer the questions.
   a. How many days were sunny? 9
   b. There were more rainy days than windy days.
   c. How many more cloudy days than sunny days were there? 2 more
   d. Which type of weather was there the most of? Cloudy

EASYTEACHING.NET