Reading a Thermometer

Below Zero

The thermometers show the temperature in degrees Celsius (°C).
Write the temperature shown on each thermometer.

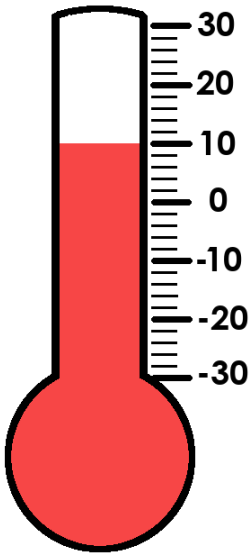

_____

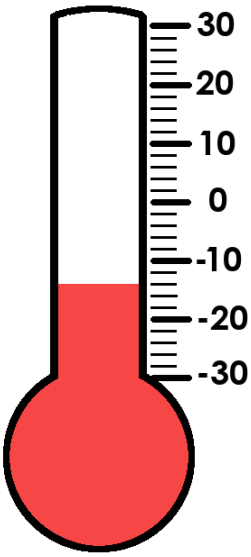

_____

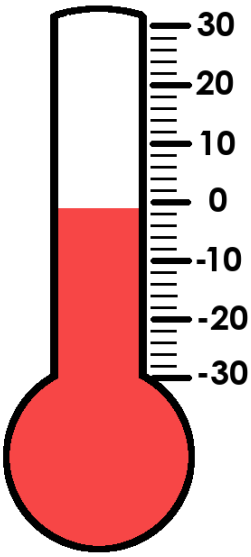

_____

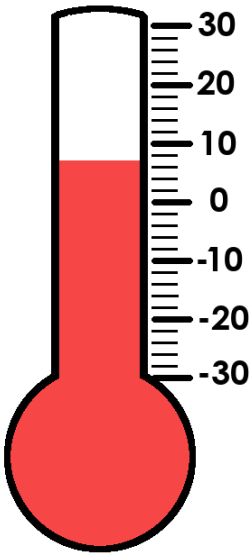

_____

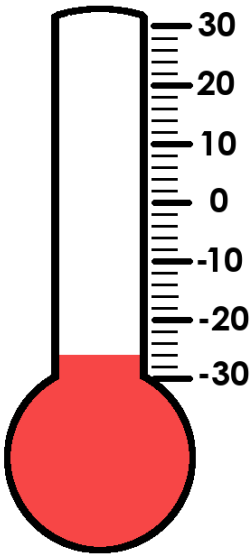

_____

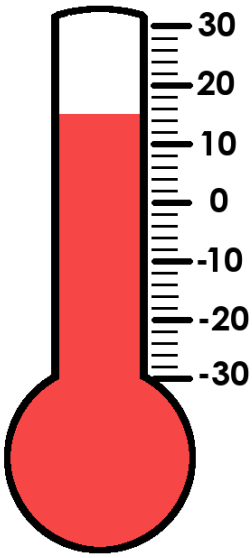

_____

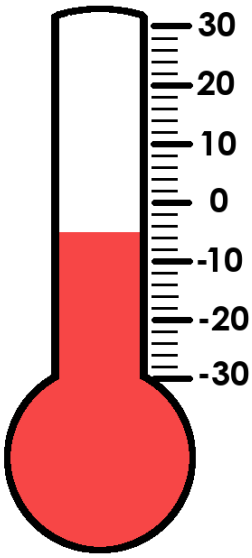

_____

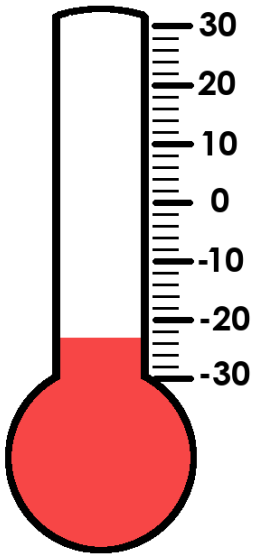

_____

EASYTEACHING.NET

Reading a Thermometer Answers

Below Zero

The thermometers show the temperature in degrees Celsius (°C).
Write the temperature shown on each thermometer.

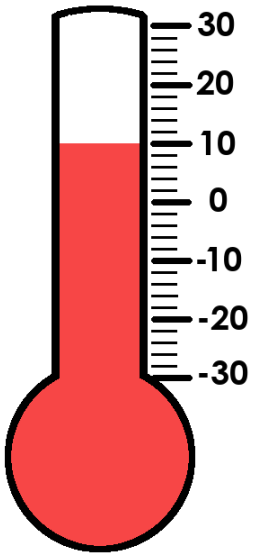

10°C

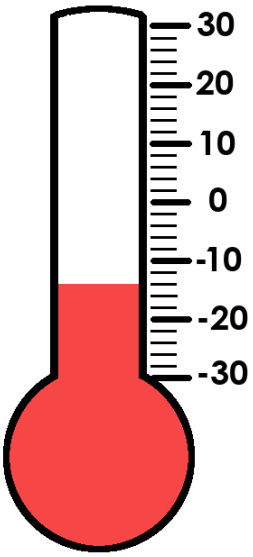

-14°C

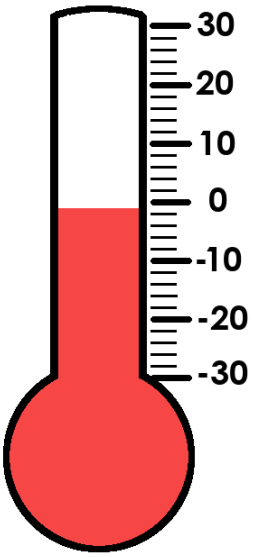

-1°C

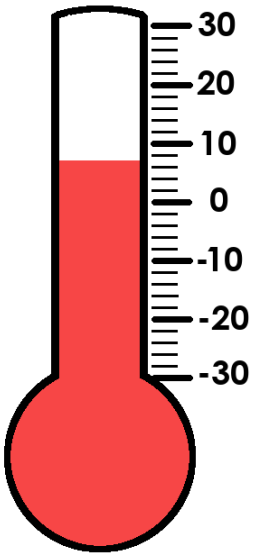

7°C

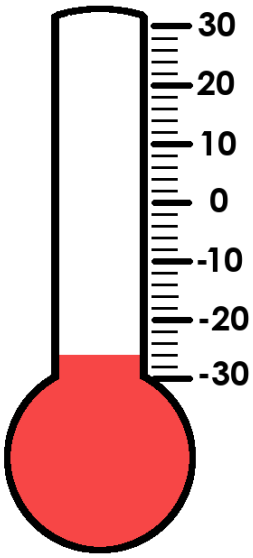

-26°C

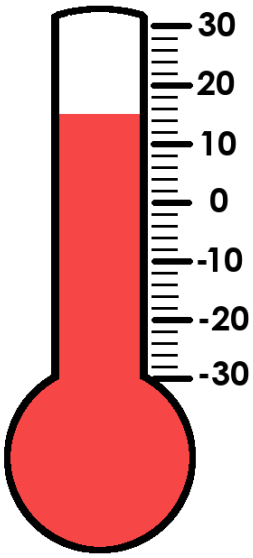

15°C

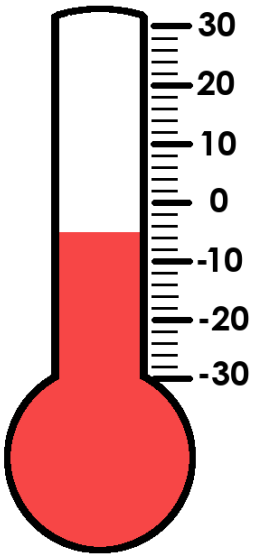

-5°C

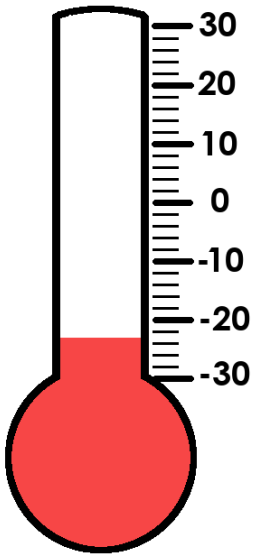

-23°C

EASYTEACHING.NET