Naming Fractions

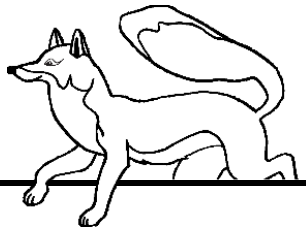

Write the name of each fraction.

a.

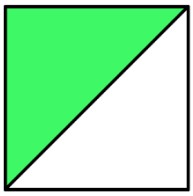

_____

b.

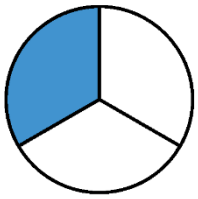

_____

c.

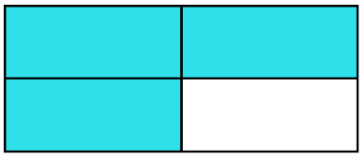

_____

d.

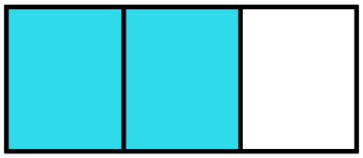

_____

e.

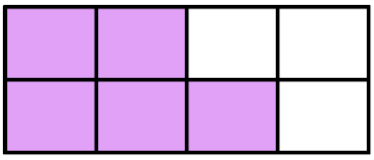

_____

f.

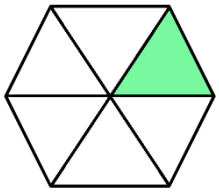

_____

g.

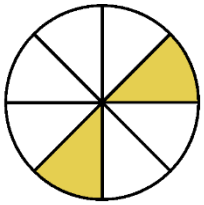

_____

h.

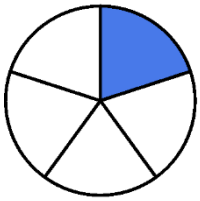

_____

i.

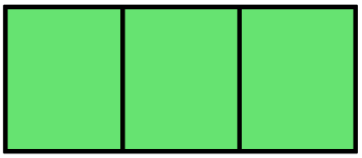

_____

j.

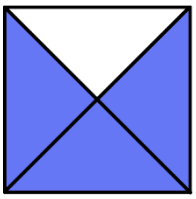

_____

k.

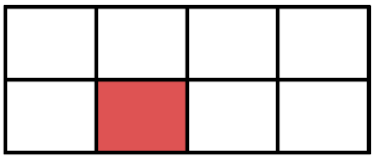

_____

l.

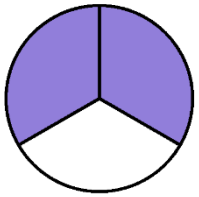

_____

m.

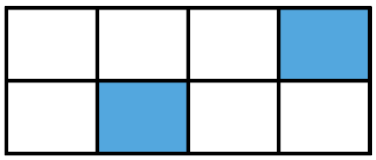

_____

n.

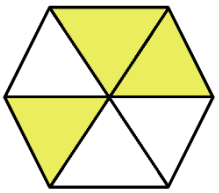

_____

o.

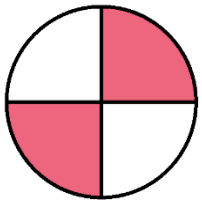

_____

EASYTEACHING.NET

Naming Fractions Answers

Write the name of each fraction.

a.

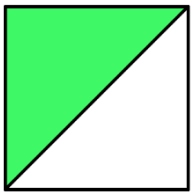

one half

b.

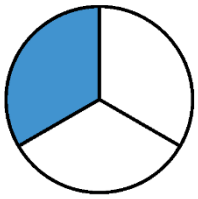

one third

c.

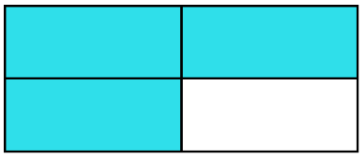

three quarters

d.

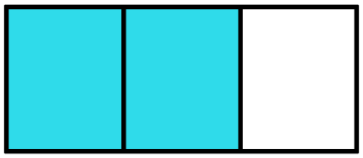

two thirds

e.

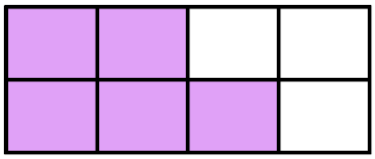

five eighths

f.

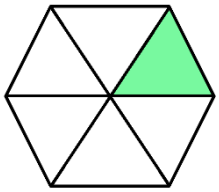

one sixth

g.

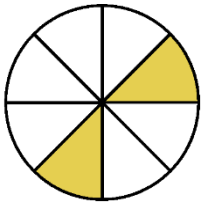

two eighths

h.

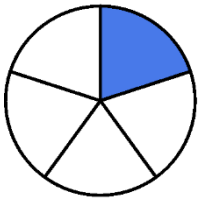

one sixth

i.

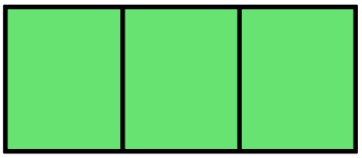

three thirds

j.

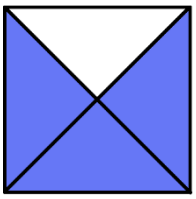

three quarters

k.

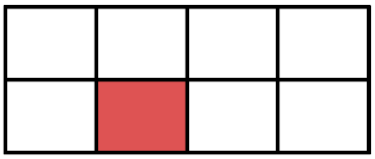

one eighth

l.

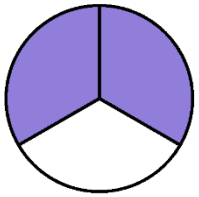

two thirds

m.

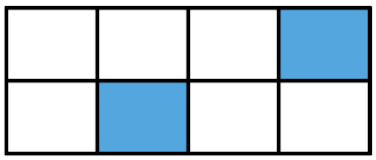

two eighths

n.

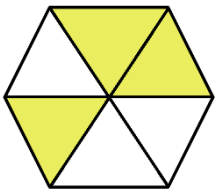

three sixths

o.

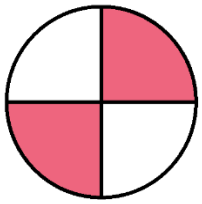

two quarters

EASYTEACHING.NET