Applying Discounts

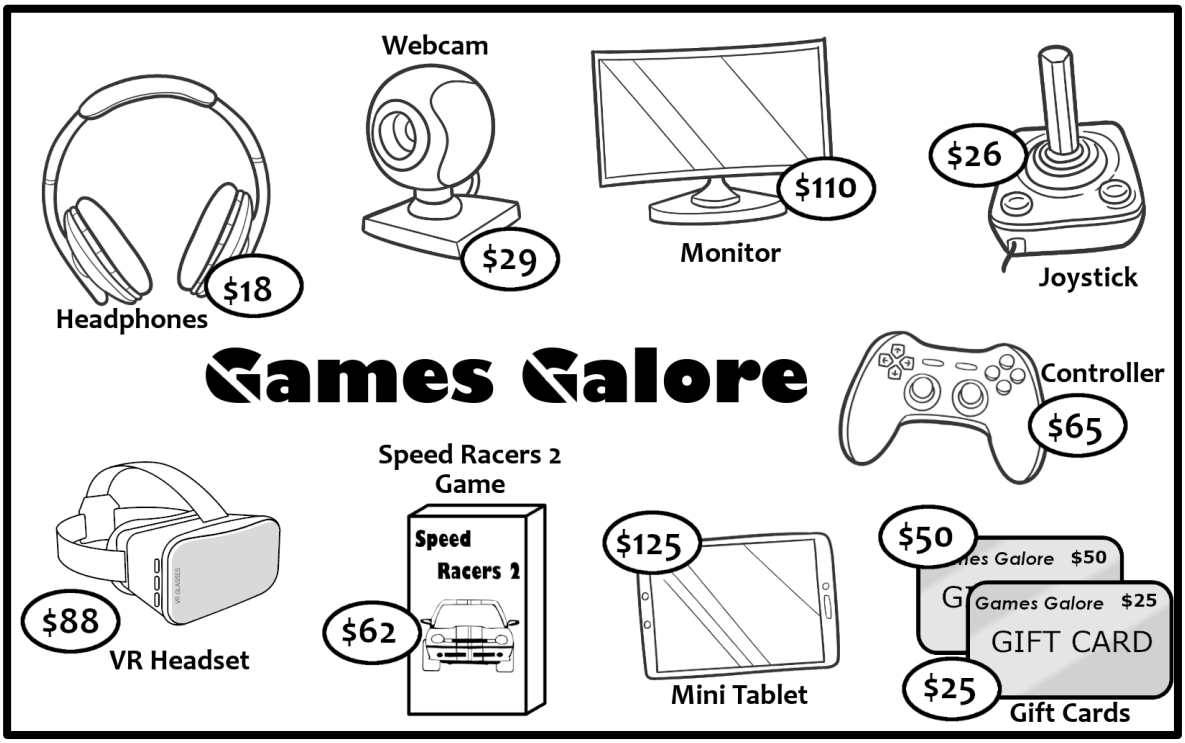

1. Apply the discount to the items below to work out the new prices.

Item	Discount	New Price
Mini Tablet	25%	_____
Webcam	20%	_____
Headphones	50%	_____
Speed Racers 2	10%	_____
$50 Gift Card	5%	_____
Monitor	40%	_____
Joystick	15%	_____

2.

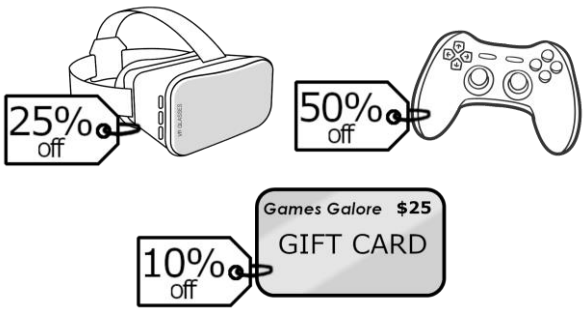

Max made the following purchases. Work out his **total spending before** and **after** the discount is applied. Calculate how much he saved in total.

Applying Discounts Answers

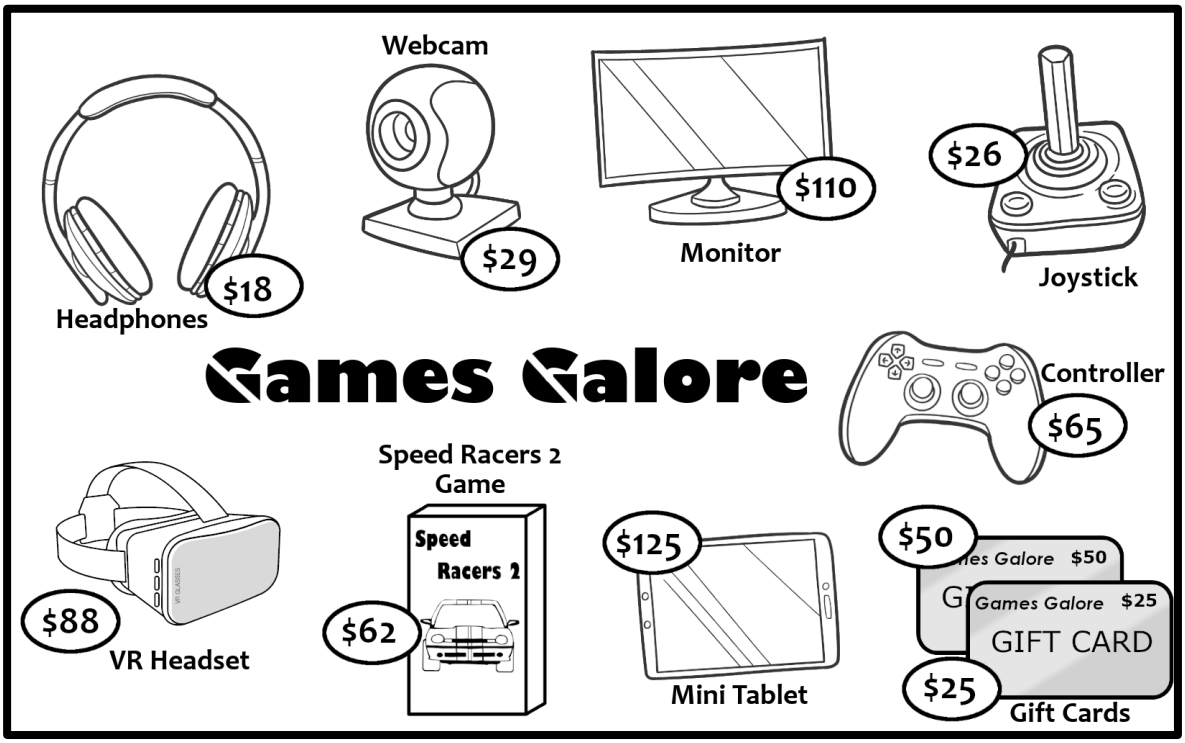

1. Apply the discount to the items below to work out the new prices.

Item	Discount	New Price
Mini Tablet	25%	$93.75
Webcam	20%	$23.20
Headphones	50%	$9
Speed Racers 2	10%	$55.80
$50 Gift Card	5%	$47.50
Monitor	40%	$66
Joystick	15%	$22.10

2.

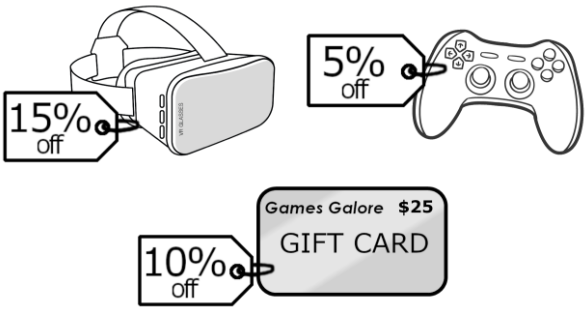

Max made the following purchases. Work out his **total spending before** and **after** the discount is applied. Calculate how much he saved in total.

Before discount	After discount
VR Headset $88	VR Headset $74.80
Controller $65	Controller $61.75
Gift Card $25	Gift Card $22.50
Total before: $178	Total after: $159.05

Total saving: $18.95