Teen Numbers

Show 11 on the ten frames

11

eleven

Trace

11 11 11 11 11

Write

11

How many times can you find the number 11? Circle them!

11	17	11		
15	18	9		
16	8	11		
19	11	13		
14	12	14		
11	17	11		

Write the numbers before and after 11

before 11 after

____ ____

Write eleven

eleven eleven

eleven

_____ _____

_____ _____

Colour 11 blocks

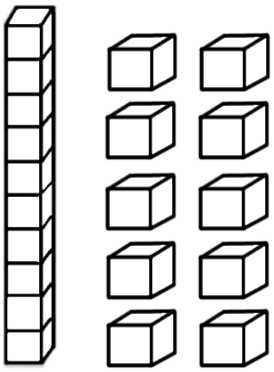

Colour 11 whales

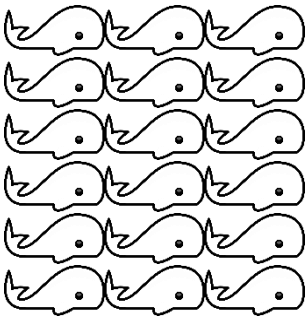

EASYTEACHING.NET

Teen Numbers

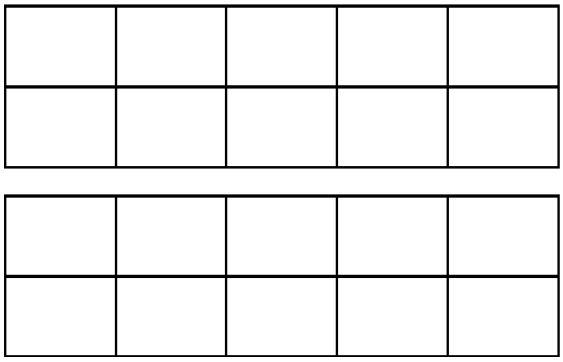

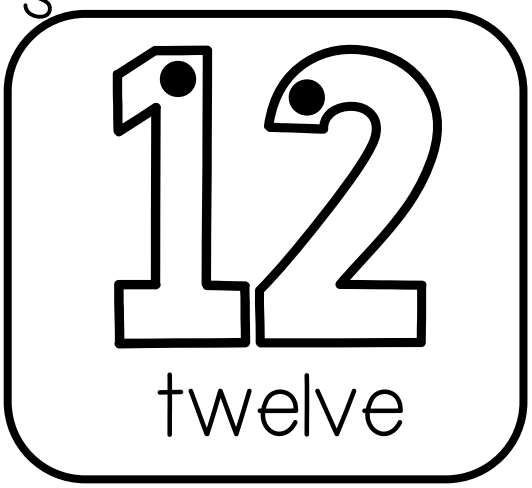

Show 12 on the ten frames

Trace

12 12 12 12 12

Write

12

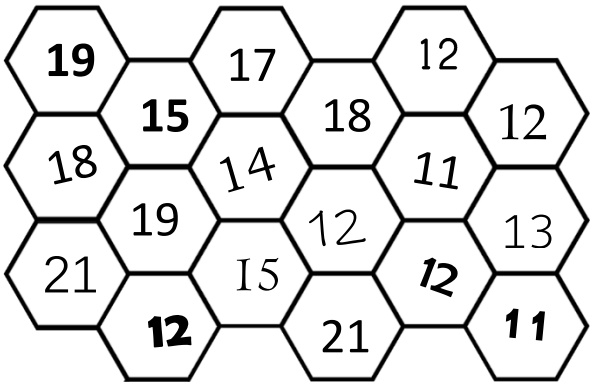

How many times can you find the number 12? Circle them!

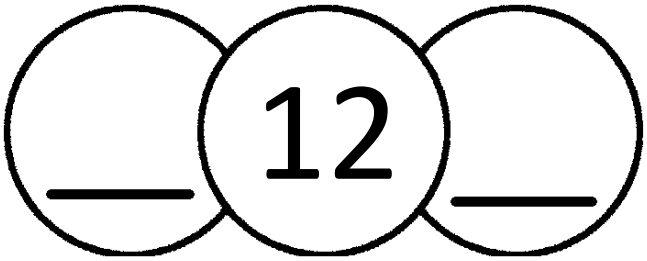

Write the numbers before and after 12

before after

Write twelve

twelve twelve

twelve

Colour 12 blocks

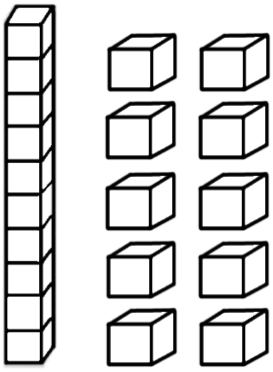

Colour 12 flowers

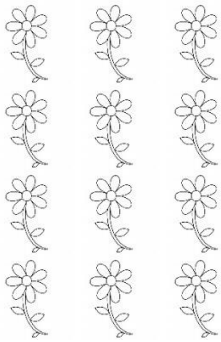

EASYTEACHING.NET

Teen Numbers

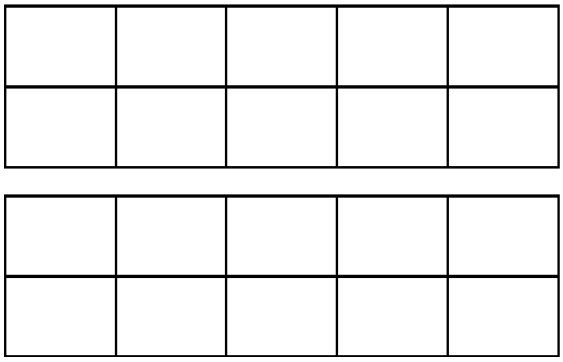

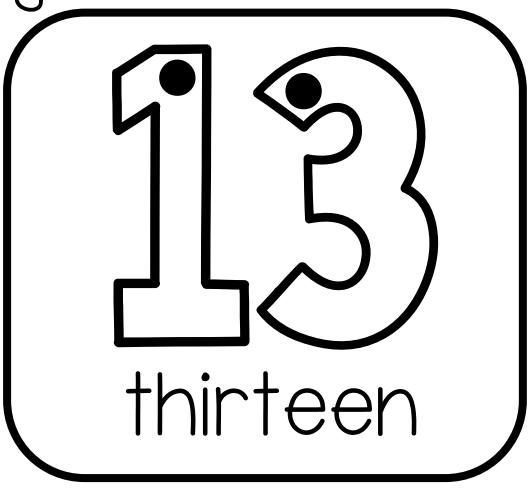

Show 13 on the ten frames

Trace

13 13 13 13 13

Write

13

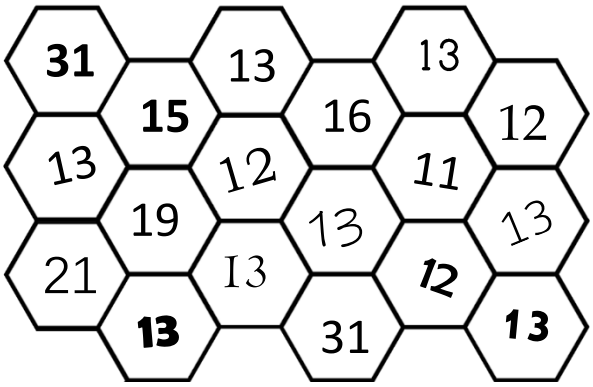

How many times can you find the number 13? Circle them!

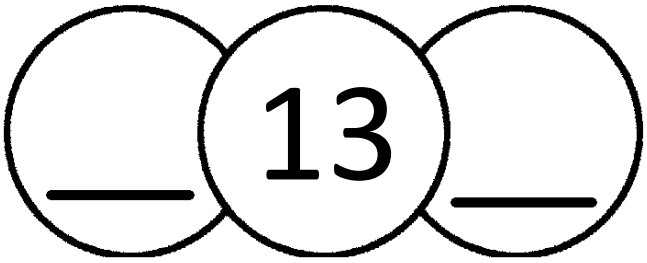

Write the numbers before and after 13

before after

Write thirteen

thirteen thirteen

thirteen

Colour 13 blocks

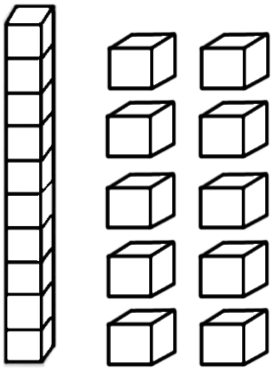

Colour 13 birds

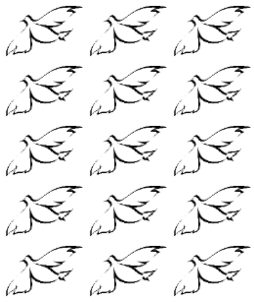

EASYTEACHING.NET

Teen Numbers

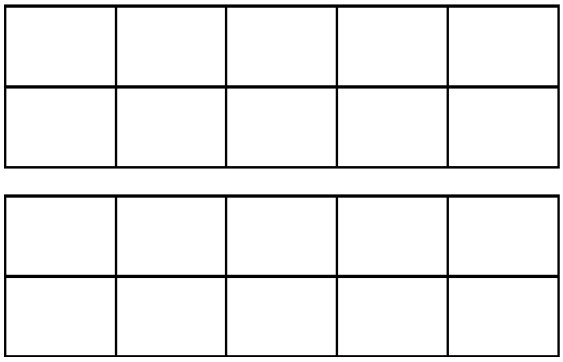

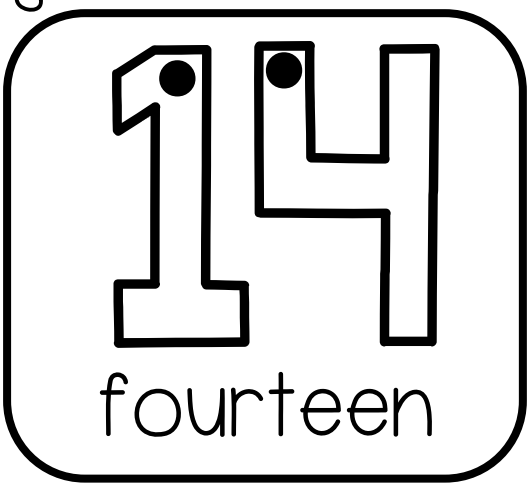

Show 14 on the ten frames

Trace

14 14 14 14 14

Write

14

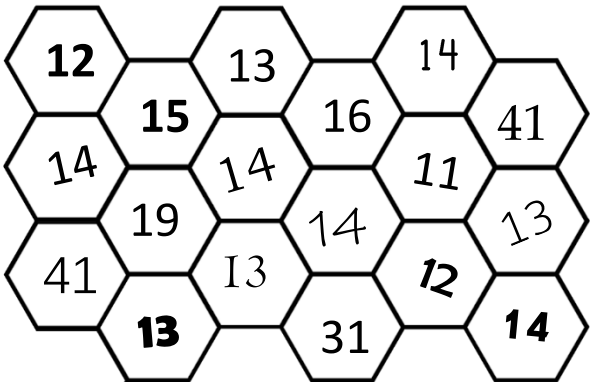

How many times can you find the number 14? Circle them!

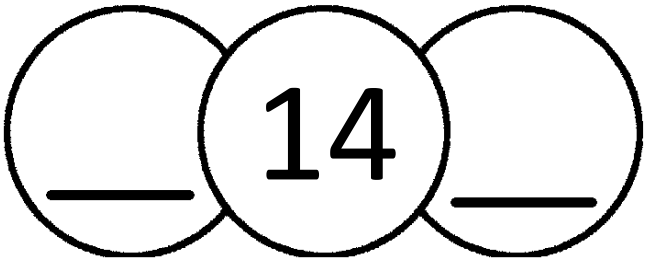

Write the numbers before and after 14

before after

Write fourteen

fourteen fourteen

fourteen

Colour 14 blocks

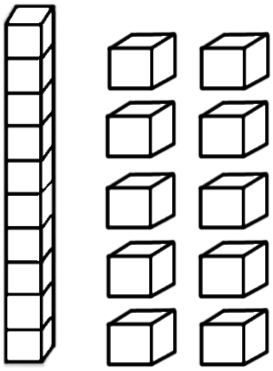

Colour 14 leaves

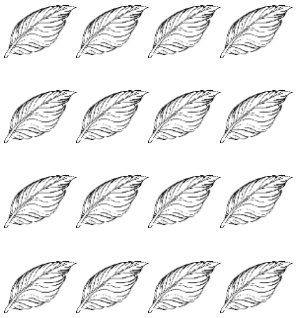

EASYTEACHING.NET

Teen Numbers

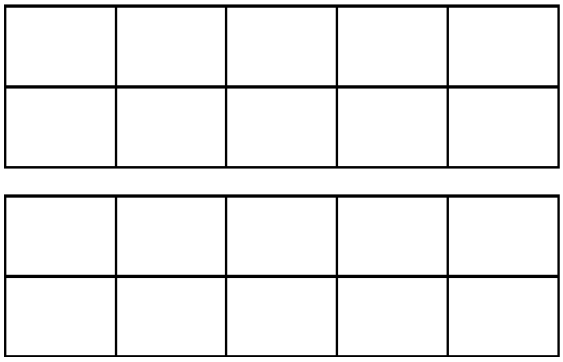

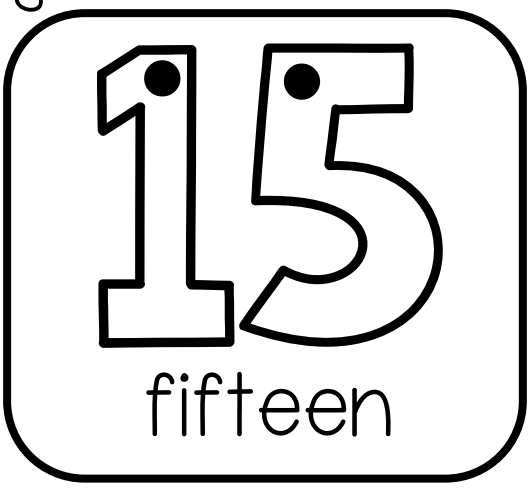

Show 15 on the ten frames

Trace

15 15 15 15 15

Write

15

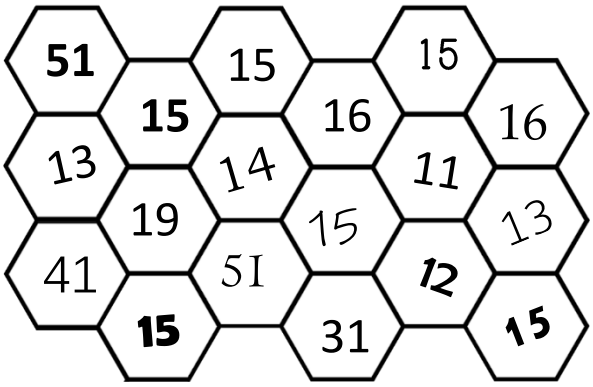

How many times can you find the number 15? Circle them!

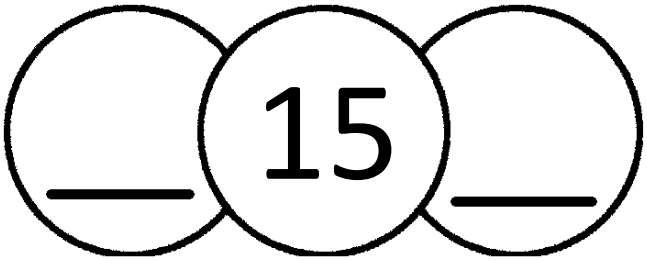

Write the numbers before and after 15

before after

Write fifteen

fifteen fifteen

fifteen

Colour 15 blocks

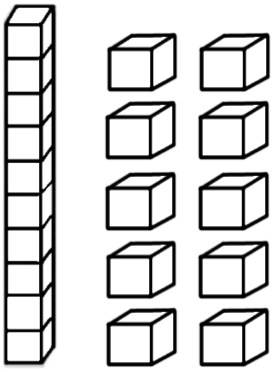

Colour 15 pigs

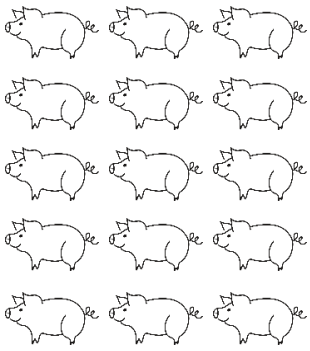

EASYTEACHING.NET

Teen Numbers

Show 16 on the ten frames

16

sixteen

Trace

16 16 16 16 16

Write

16

How many times can you find the number 16? Circle them!

16	16	61		
15	15	19		
13	14	16		
16	16	13		
14	19	12		
12	61	16		

Write the numbers before and after 16

before after

___ 16 ___

Write sixteen

sixteen sixteen

sixteen

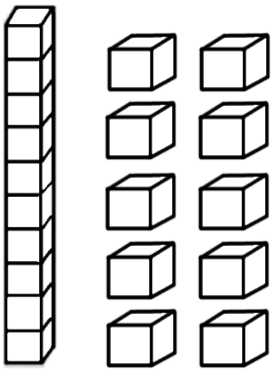

Colour 16 blocks

Colour 16 squares

EASYTEACHING.NET

Teen Numbers

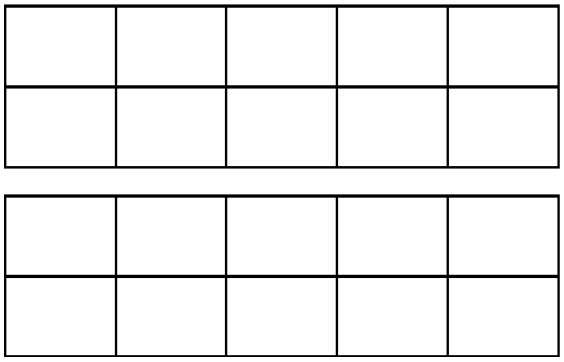

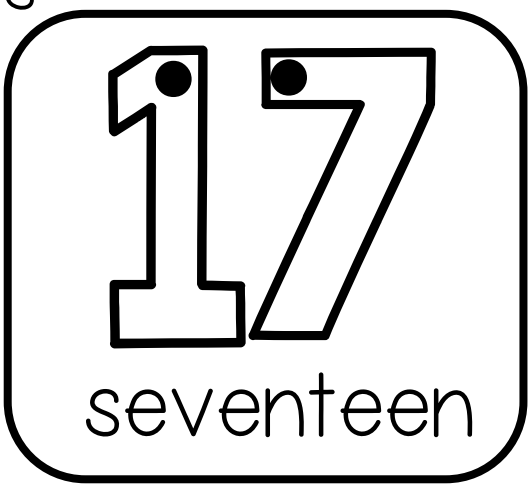

Show 17 on the ten frames

Trace

17 17 17 17 17

Write

17

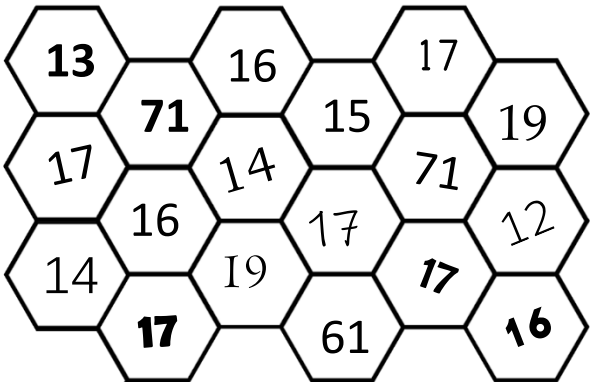

How many times can you find the number 17? Circle them!

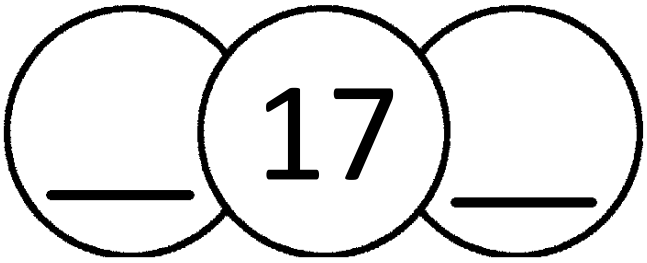

Write the numbers before and after 17

before after

Write seventeen

seventeen seventeen

seventeen

Colour 17 blocks

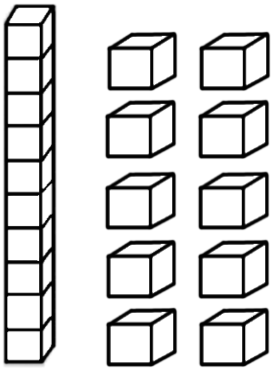

Colour 17 balls

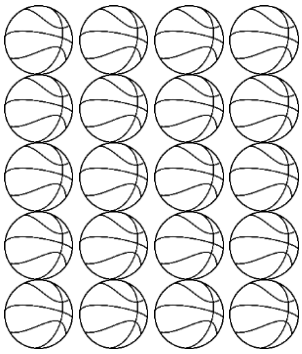

EASYTEACHING.NET

Teen Numbers

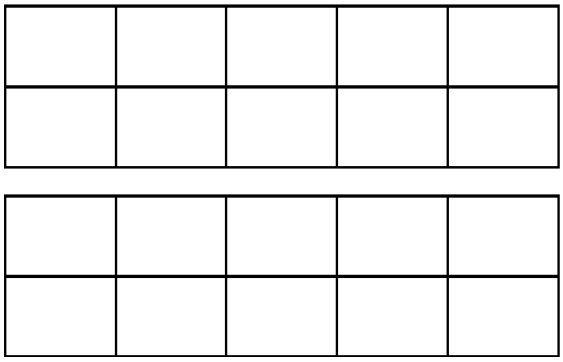

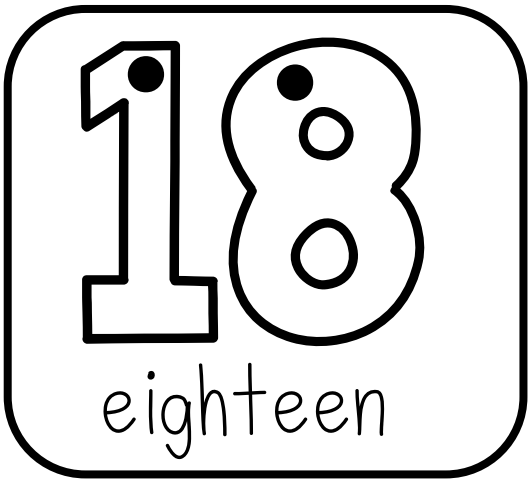

Show 18 on the ten frames

Trace

18 18 18 18 18

Write

18

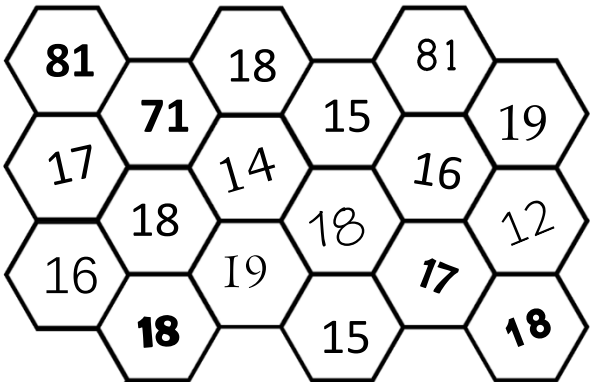

How many times can you find the number 18? Circle them!

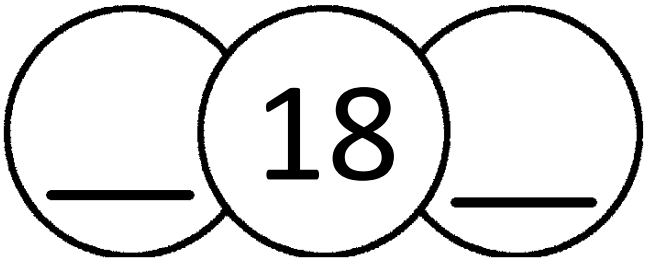

Write the numbers before and after 18

before after

Write eighteen

eighteen eighteen

eighteen

Colour 18 blocks

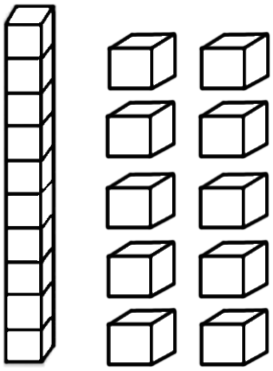

Colour 18 stars

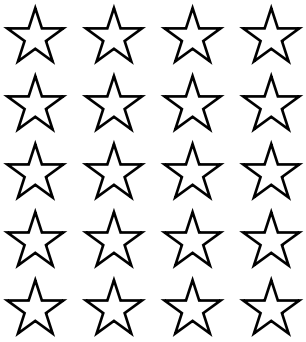

EASYTEACHING.NET

Teen Numbers

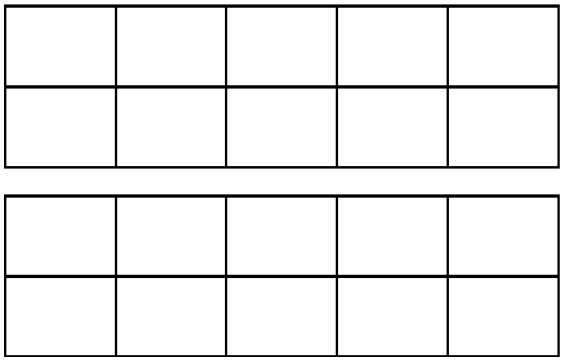

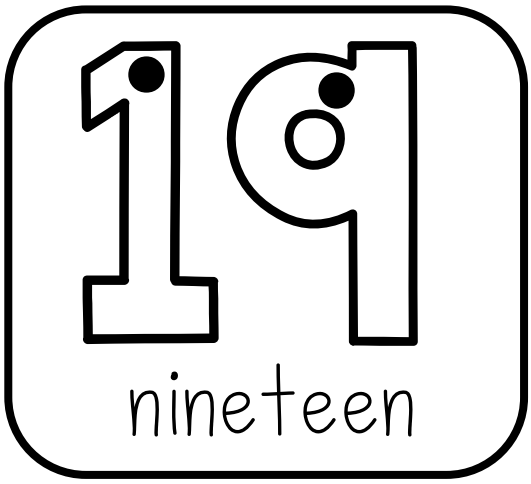

Show 19 on the ten frames

Trace

19 19 19 19 19

Write

19

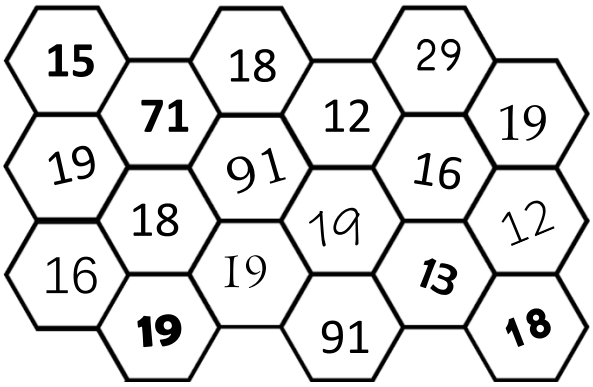

How many times can you find the number 19? Circle them!

Write the numbers before and after 19

before after

___ 19 ___

Write nineteen

nineteen nineteen

nineteen

Colour 19 blocks

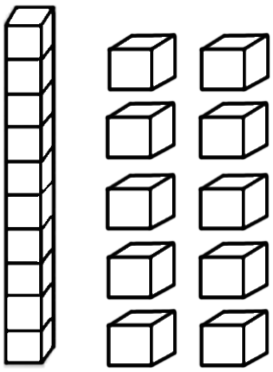

Colour 19 triangles

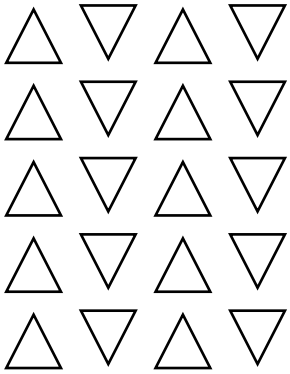

EASYTEACHING.NET