Using a Compass

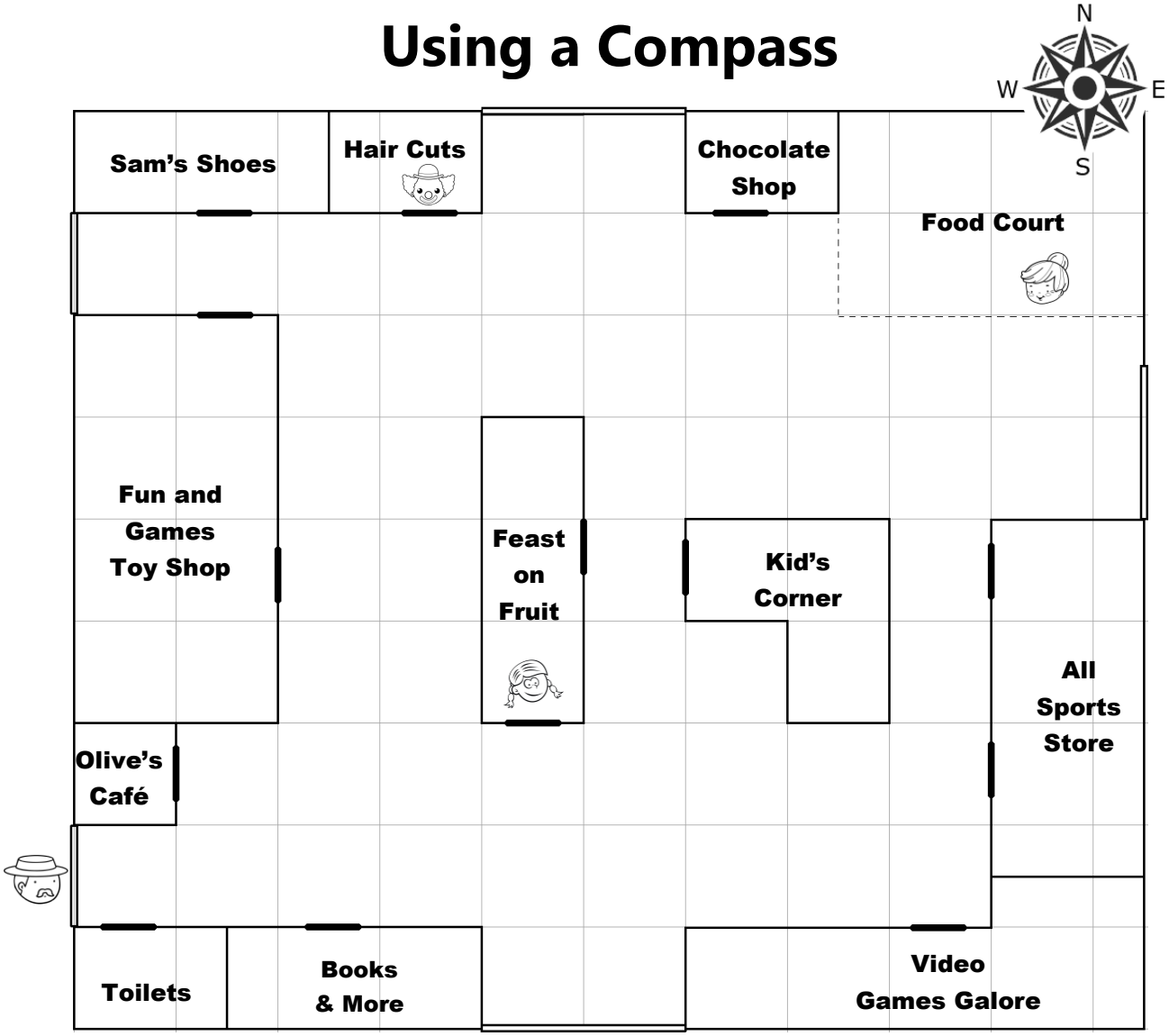

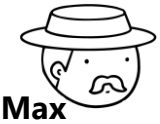

Draw the path each person takes using a different colour pencil.
Write their new locations.

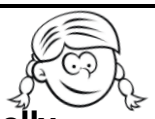

Max

3 squares east, 6 squares north, 1 square west, 1 square north.

Max's new location: _____

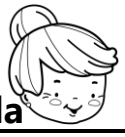

Molly

1 square south, 1 square east, 3 squares north, 3 squares east, 5 squares south.

Molly's new location: _____

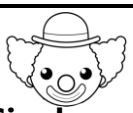

Ella

1 square south, 7 squares west, 4 squares south, 2 squares west.

Ella's new location: _____

Giggles

4 squares south, 2 squares west, 3 squares north, 5 squares east, 1 square north.

Giggles' new location: _____

Show how you can get from Video Games Galore to the Chocolate Shop

_____ _____

Your name!

EASYTEACHING.NET

Using a Compass Answers

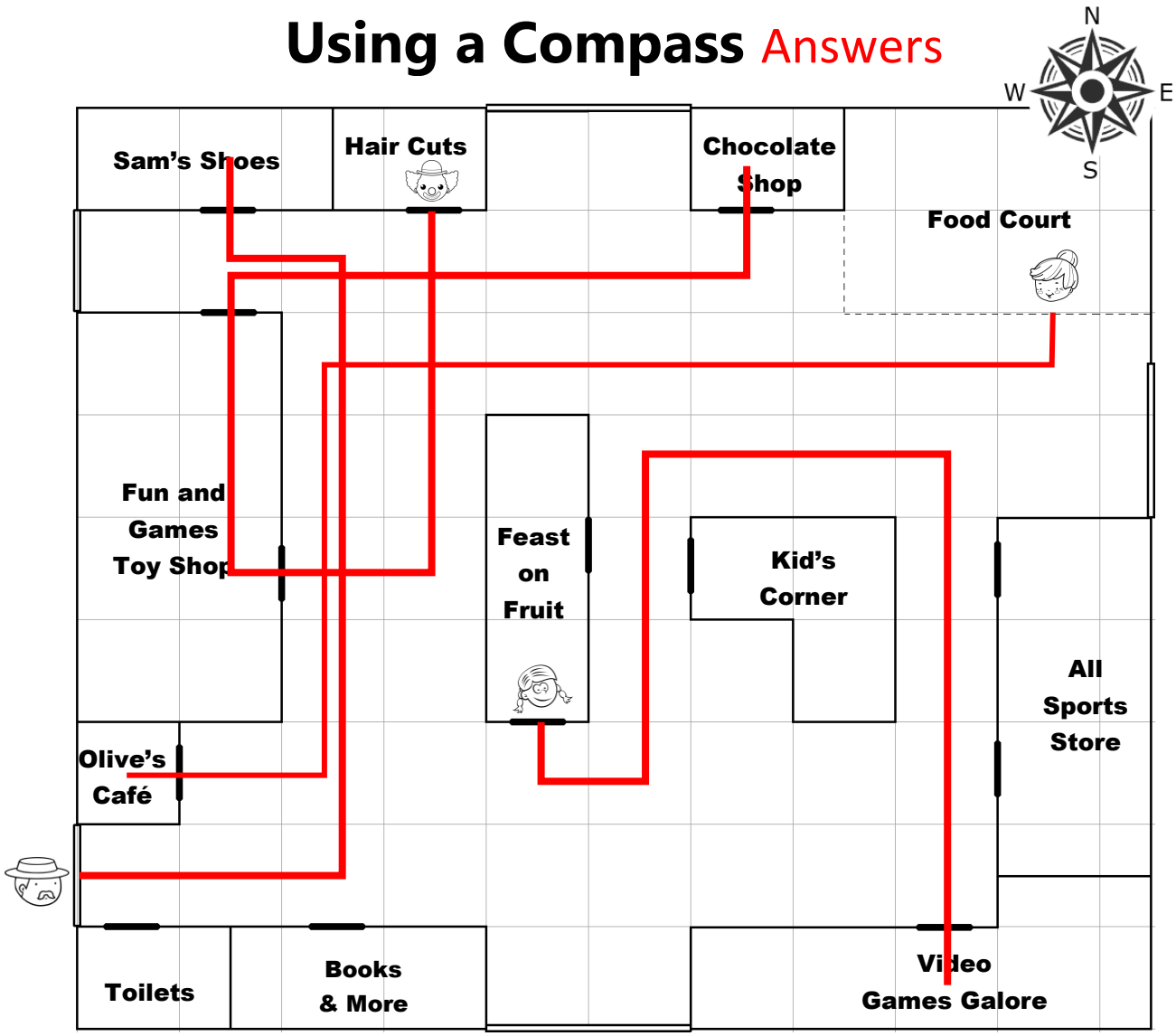

Draw the path each person takes using a different colour pencil.
Write their new locations.

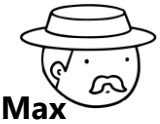 Max	3 squares east, 6 squares north, 1 square west, 1 square north. Max's new location: Sam's Shoes
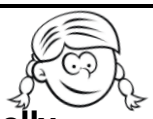 Molly	1 square south, 1 square east, 3 squares north, 3 squares east, 5 squares south. Molly's new location: Video Games Galore
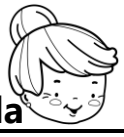 Ella	1 square south, 7 squares west, 4 squares south, 2 squares west. Ella's new location: Olive's Café
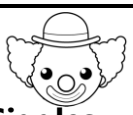 Giggles	4 squares south, 2 squares west, 3 squares north, 5 squares east, 1 square north. Giggles' new location: Chocolate Shop
_____ Your name!	Show how you can get from Video Games Galore to the Chocolate Shop Answers will vary.

EASYTEACHING.NET